Bar Charts

I can draw bar charts.

1.

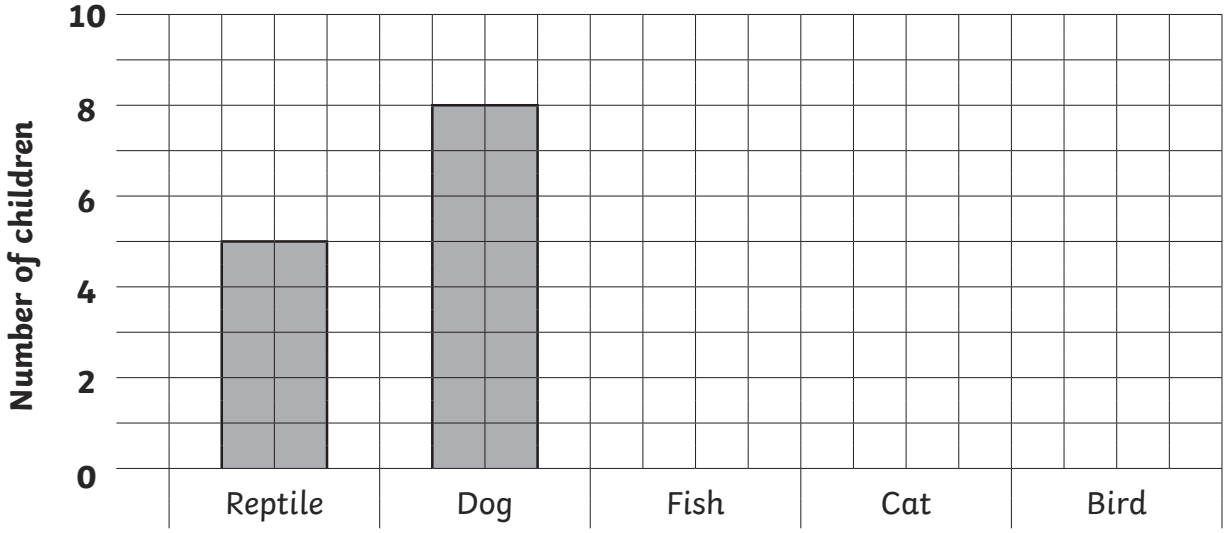

A group of children record their favourite pets. Here are the results. Complete the bar chart using the information in the table.

Favourite Pet	Reptile	Dog	Fish	Cat	Bird
Number of Children	5	8	8	7	6

People's favourite Pets

Type of pet

2.

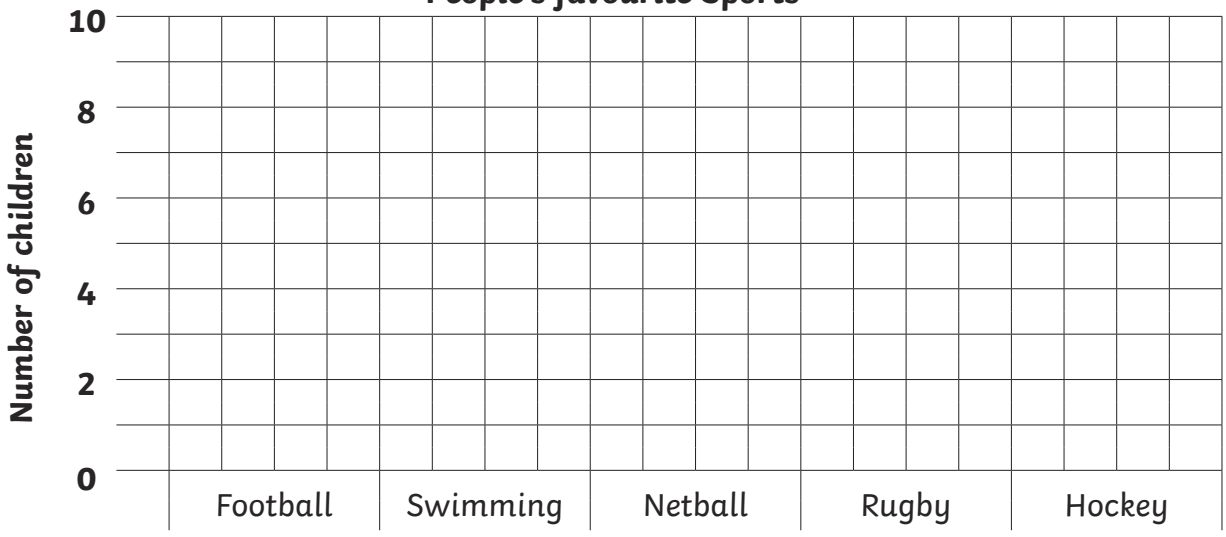

The favourite sport of some children is recorded. Here are the results.Complete the bar chart on the grid below from the given information.

Favourite Sport	Football	Swimming	Netball	Rugby	Hockey
Number of Children	9	10	8	5	7

People's favourite Sports

Sport

visit twinkl.com

3.

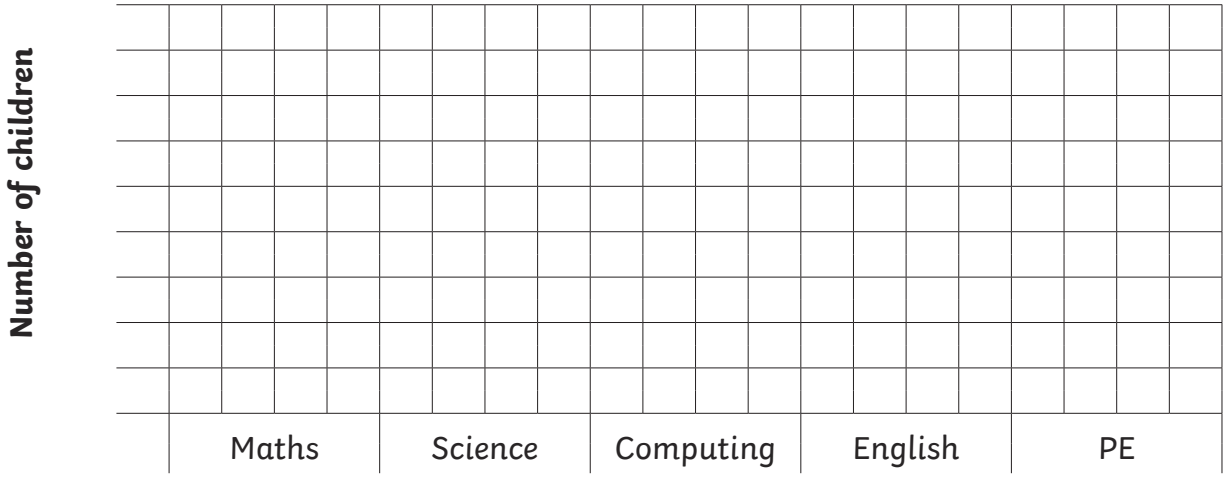

The favourite subject of some children is collected. Here are the results.
   Complete the bar chart on the grid below from the given information. Decide on a scale that fits the grid given.

Favourite Subject	Maths	Science	Computing	English	PE
Number of children	13	7	11	14	12

People's favourite Subject

4.

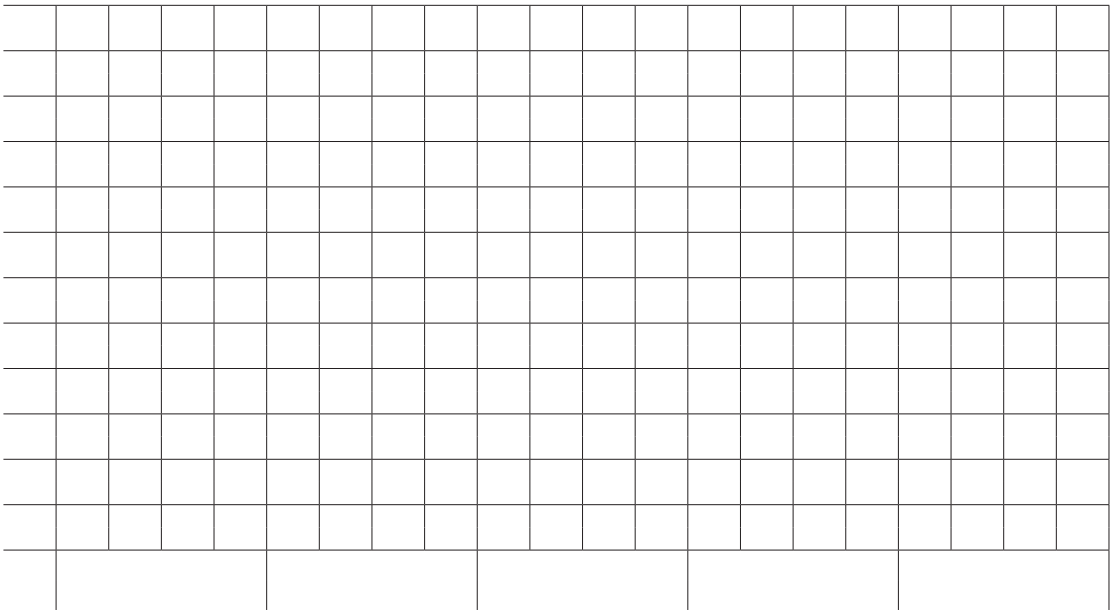

The favourite food of some children is collected. Here are the results.
   Complete the bar chart on the grid below from the given information.

Favourite Food	Pizza	Fish and Chips	Curry	Spaghetti Bolognese	Chilli
Number of Children	21	7	11	14	12

visit twinkl.com

Bar Charts - Answers

1.

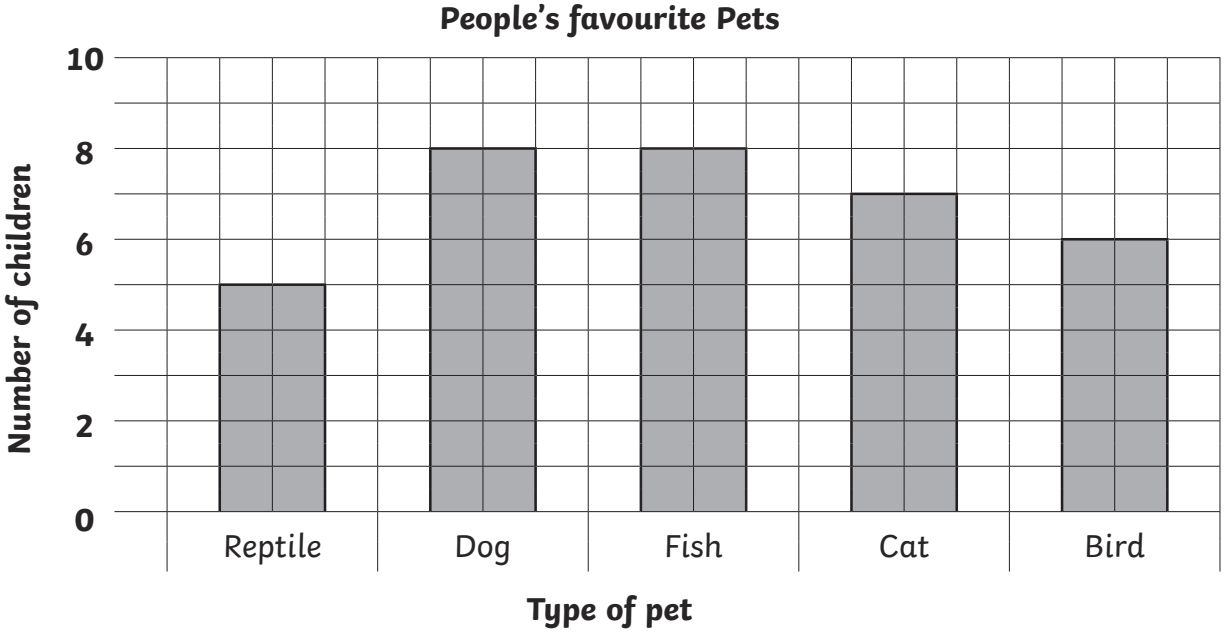

2.

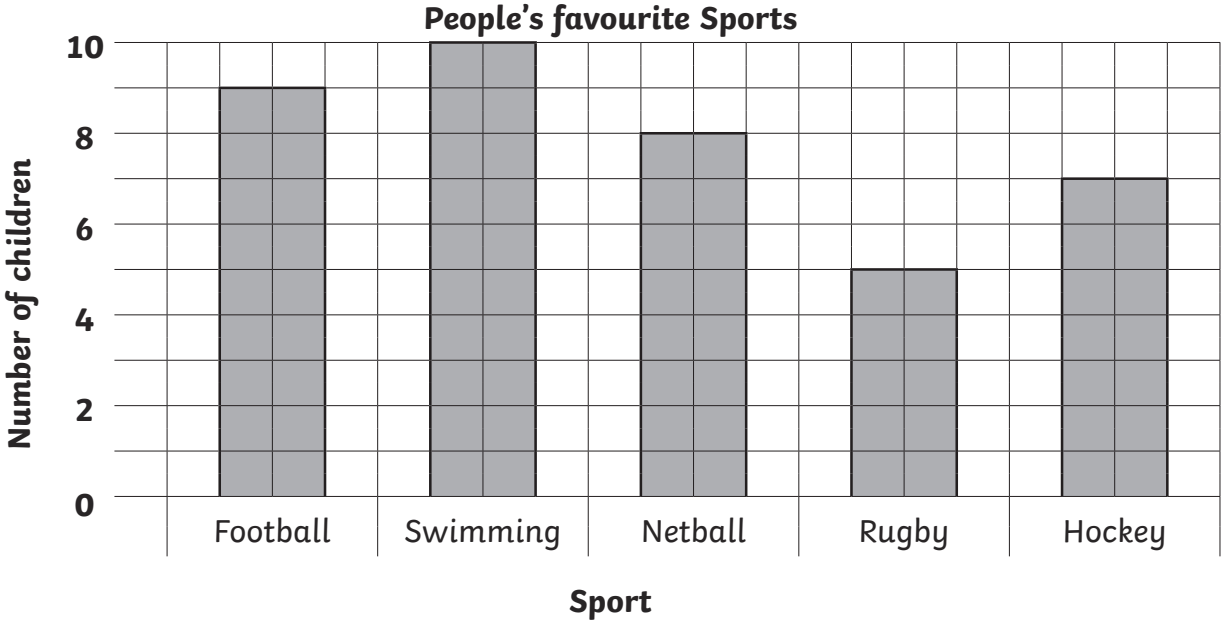