Bar Charts

I can draw bar charts.

1.

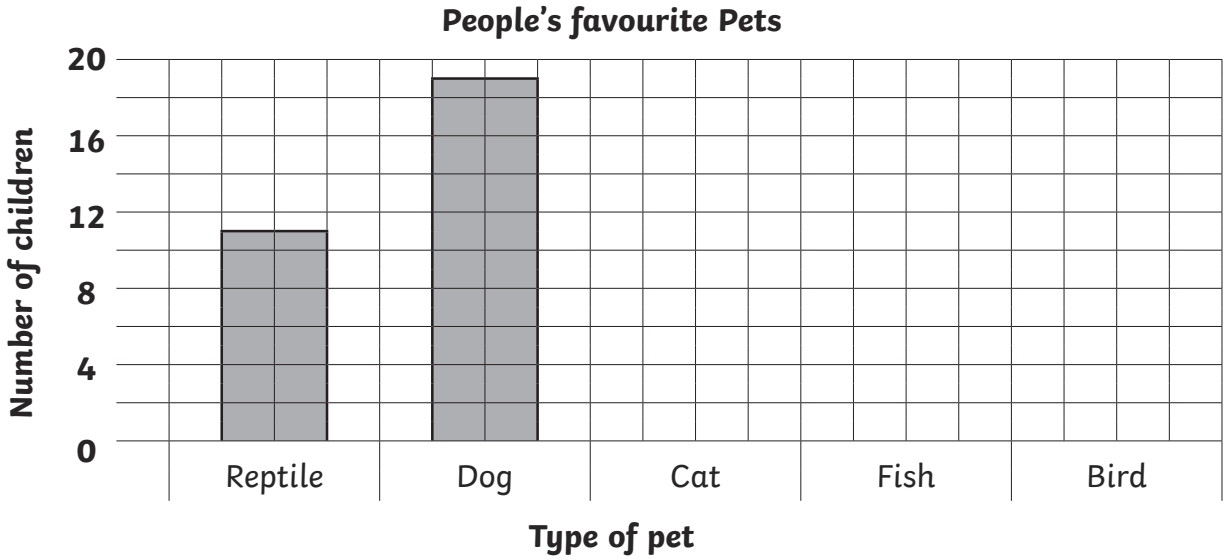

A group of children record their favourite pets. Here are the results.
   Complete the bar chart and table using the information given below.

Favourite Pet	Reptile	Dog	Cat	Fish	Bird
Number of Children			18	8	9

2.

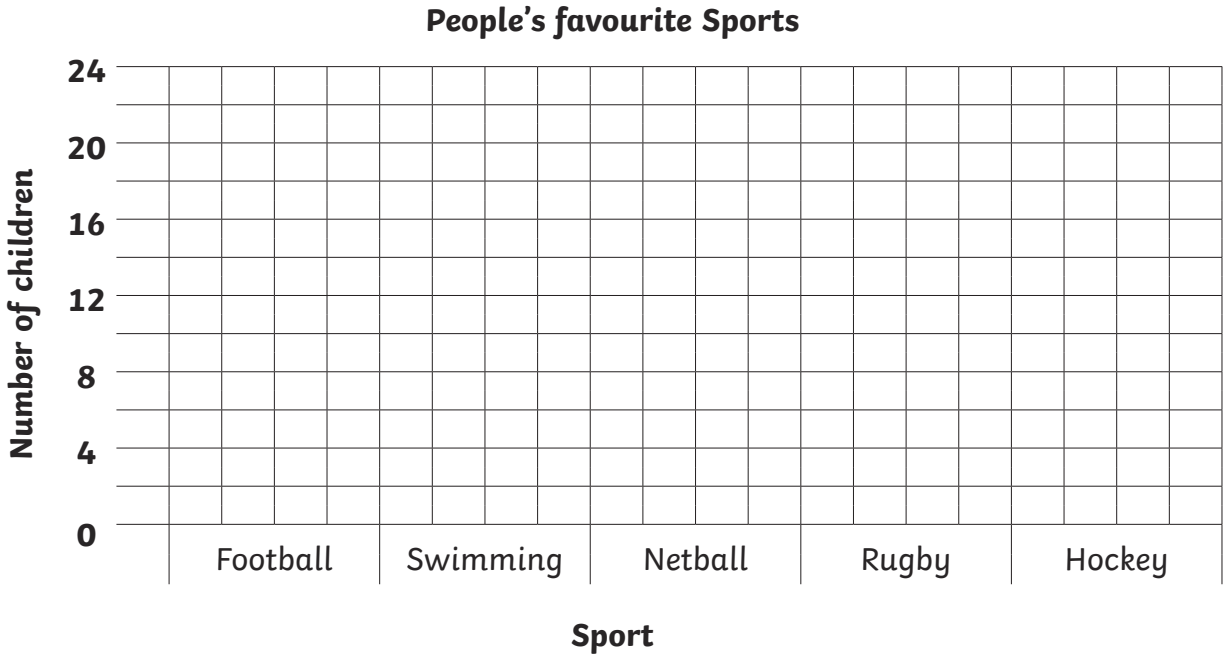

The favourite sport of some children is recorded. Here are the results.Complete the bar chart on the grid below from the given information.

Favourite Sport	Football	Swimming	Netball	Rugby	Hockey
Number of Children	24	18	10	13	6

visit twinkl.com

3.

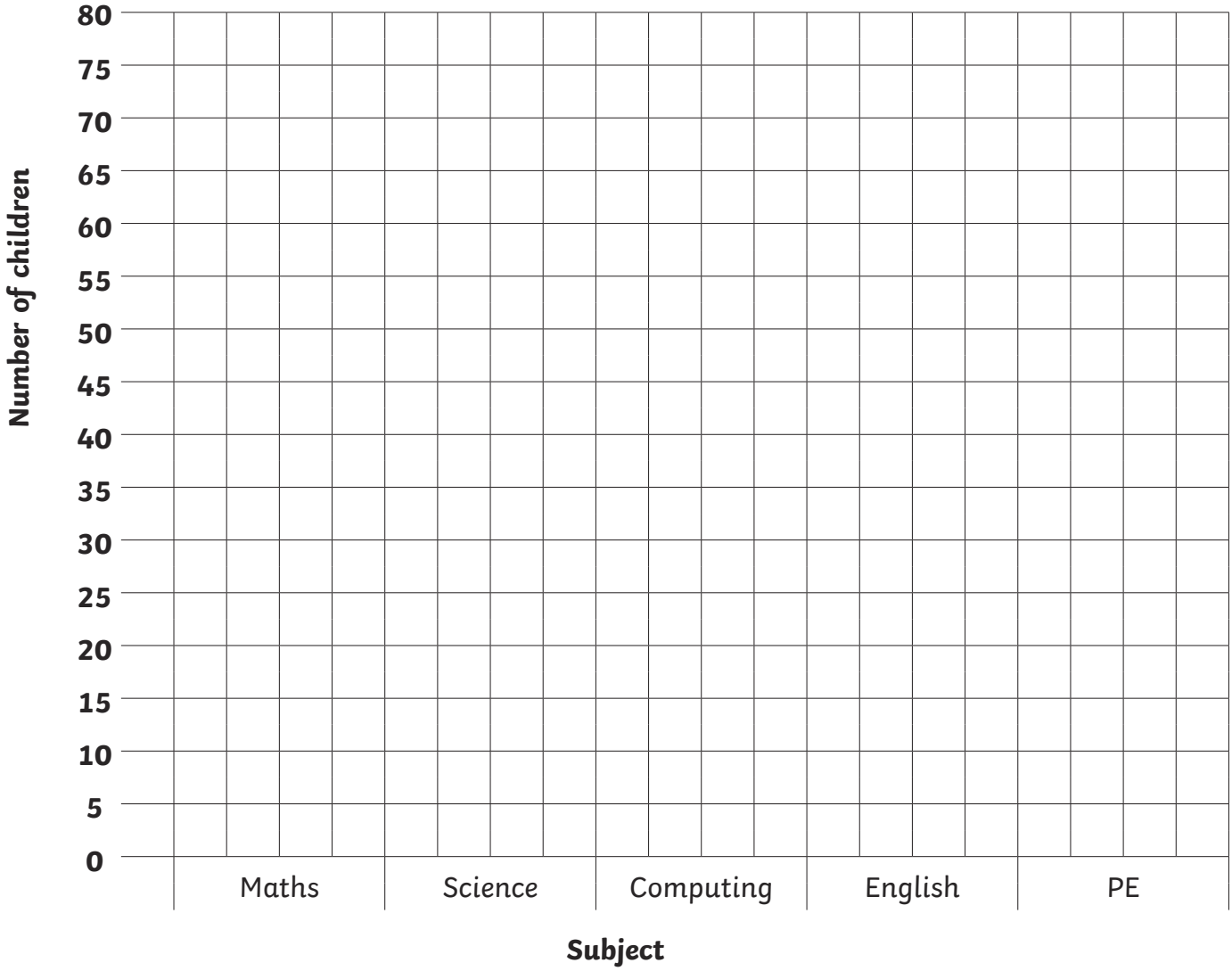

The favourite subject of all the children in a school is collected. Here are the results. Complete the bar chart on the grid below from the given information.

Favourite Subject	Maths	Science	Computing	English	PE
Number of Children	76	52	69	38	44

People's favourite Subjects

visit twinkl.com

Bar Charts - Answers

1.

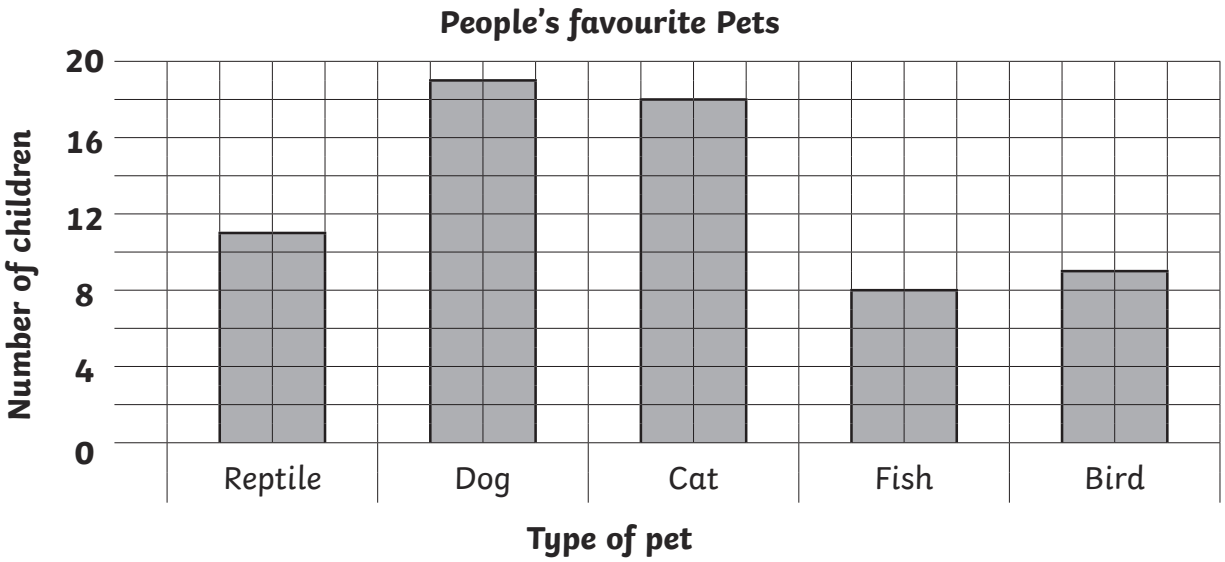

Favourite Pet	Reptile	Dog	Cat	Fish	Bird
Number of Children	11	19	18	8	9

2.

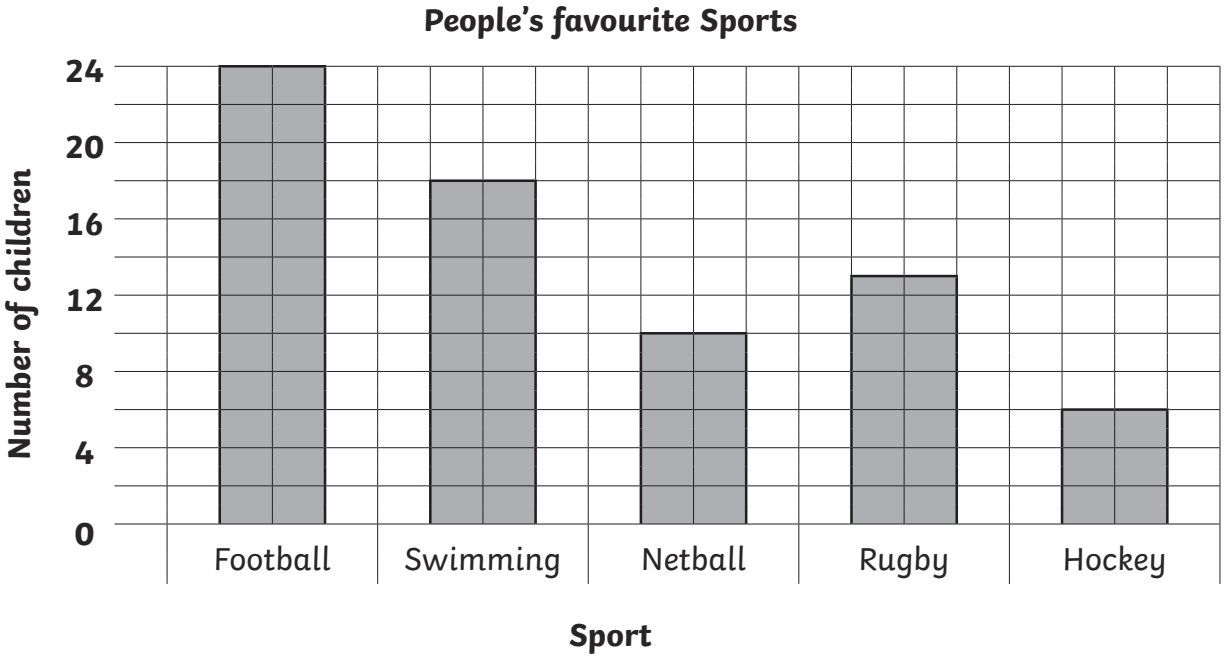

3.

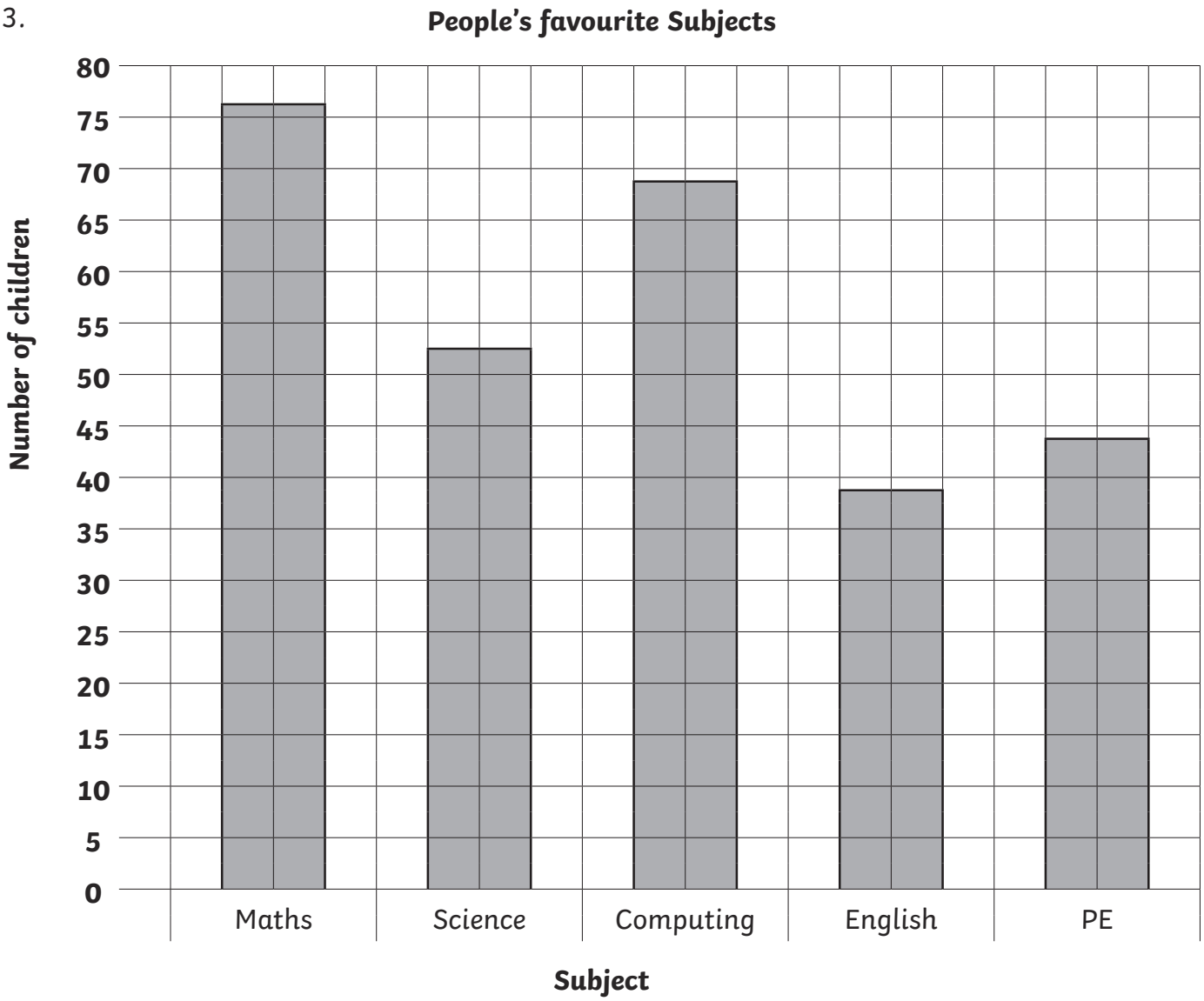
People's favourite Subjects
Number of children
80
75
70
65
60
55
50
45
40
35
30
25
20
15
10
5
0
Maths
Science
Computing
English
PE
Subject