NC objective: recognise and show, using diagrams, equivalent fractions with small denominators

Complete the table.

Pictorial representations	Fraction	Words
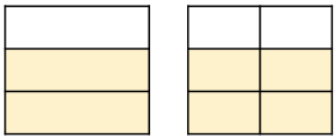	$\frac{2}{3} = \frac{4}{6}$	Two thirds is equivalent to four sixths.
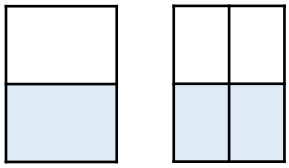		_____ is equivalent to _____
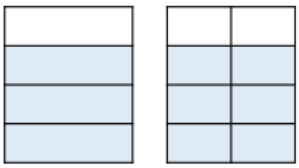		_____ is equivalent to _____
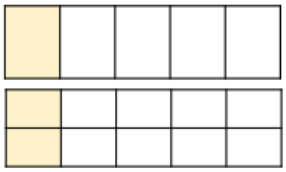		_____ is equivalent to _____
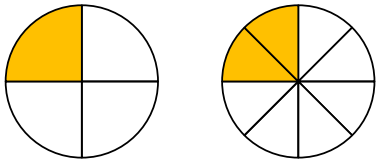		_____ is equivalent to _____
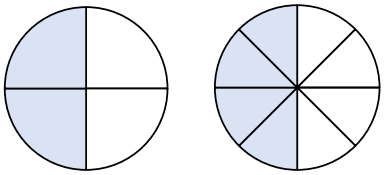		_____ is equivalent to _____
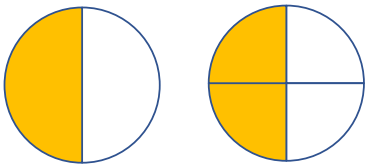		_____ is equivalent to _____
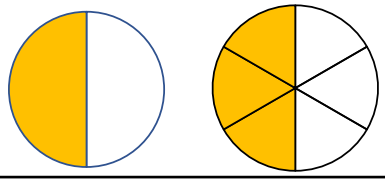		_____ is equivalent to _____