Romans

The Invasions

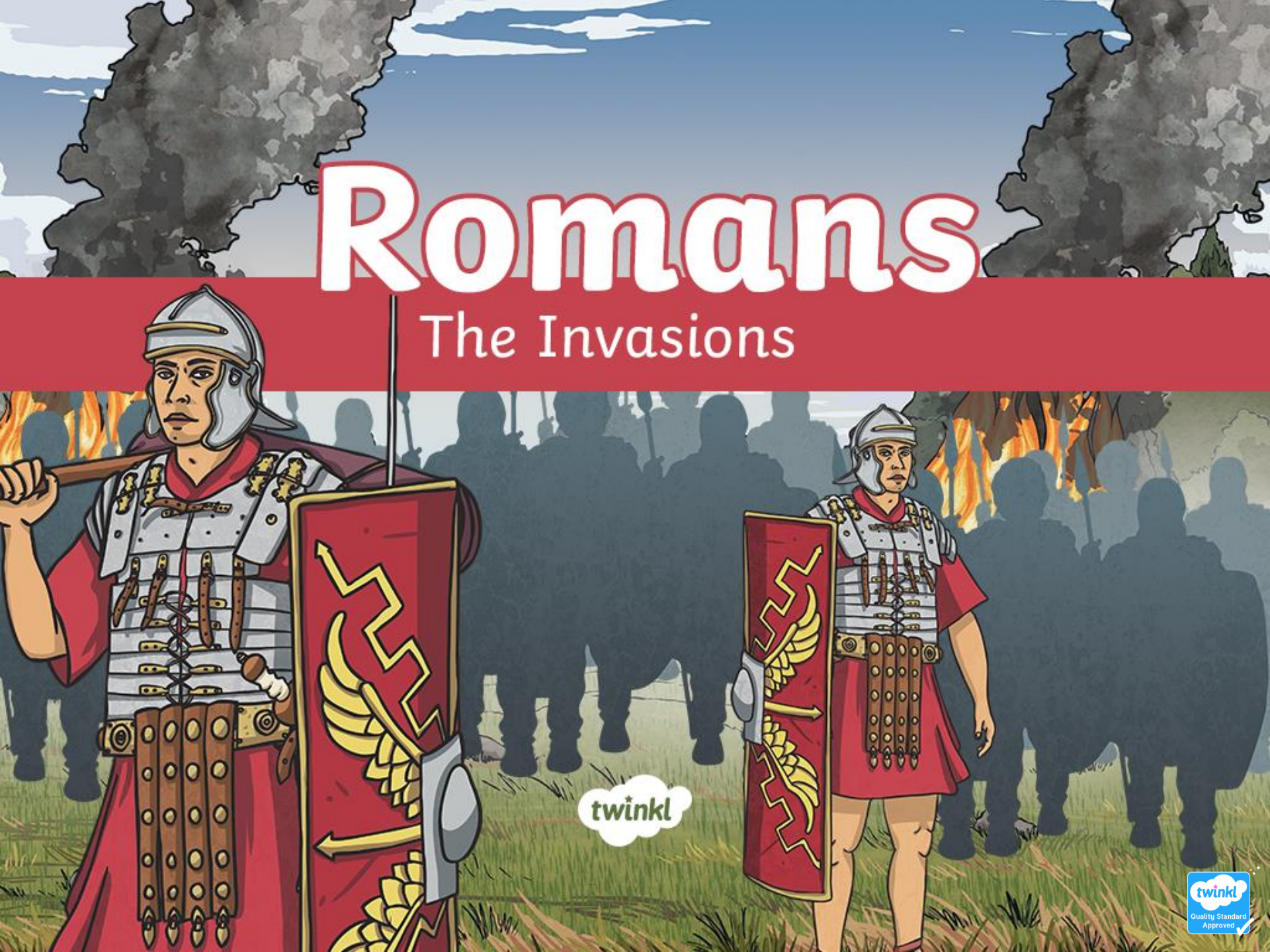

twinkl
Quality Standard
Approved

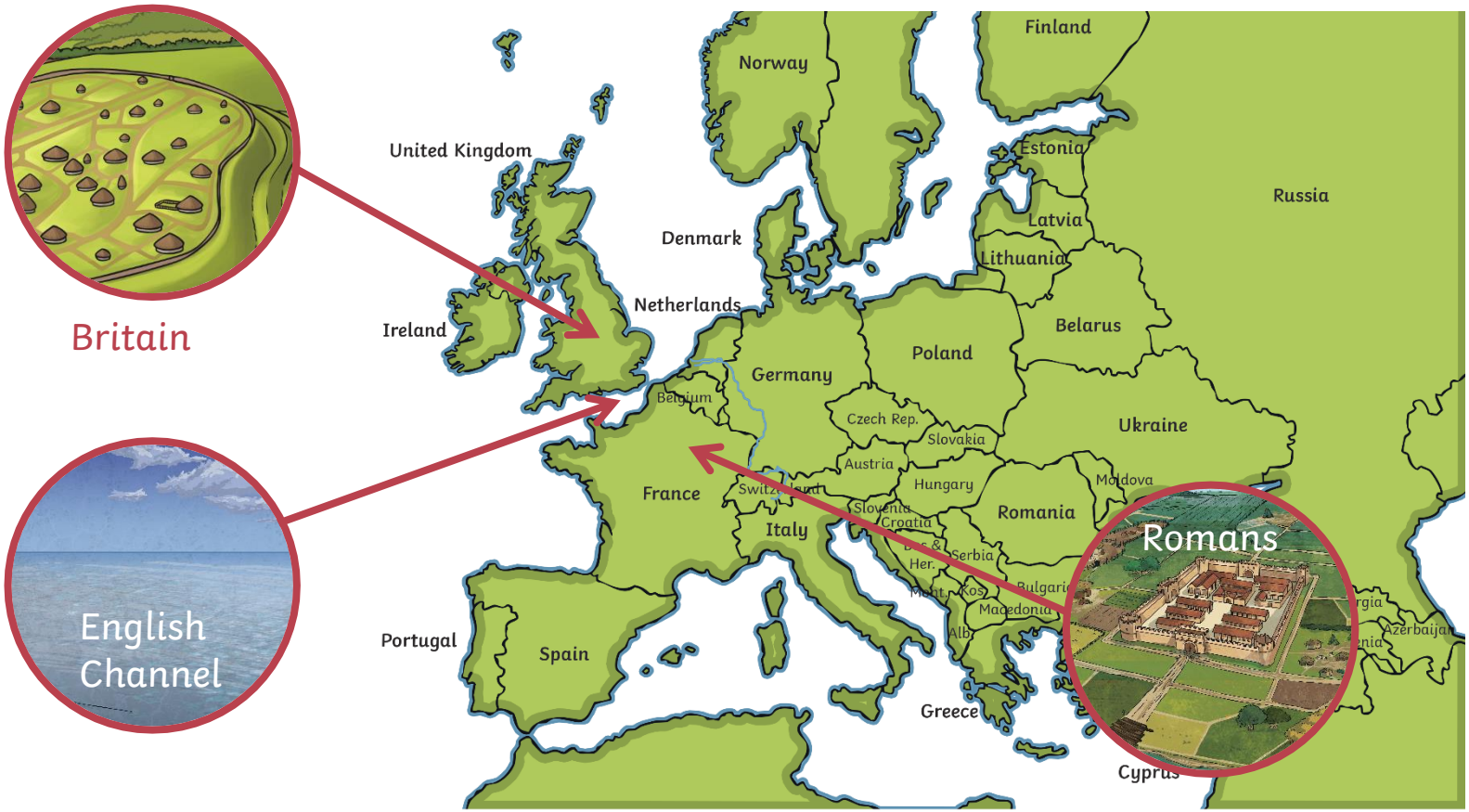

In 55 BC, the Romans already ruled the country that we know today as France. The Romans called it Gallia and were just across the English Channel.

55 BC: The First Raid

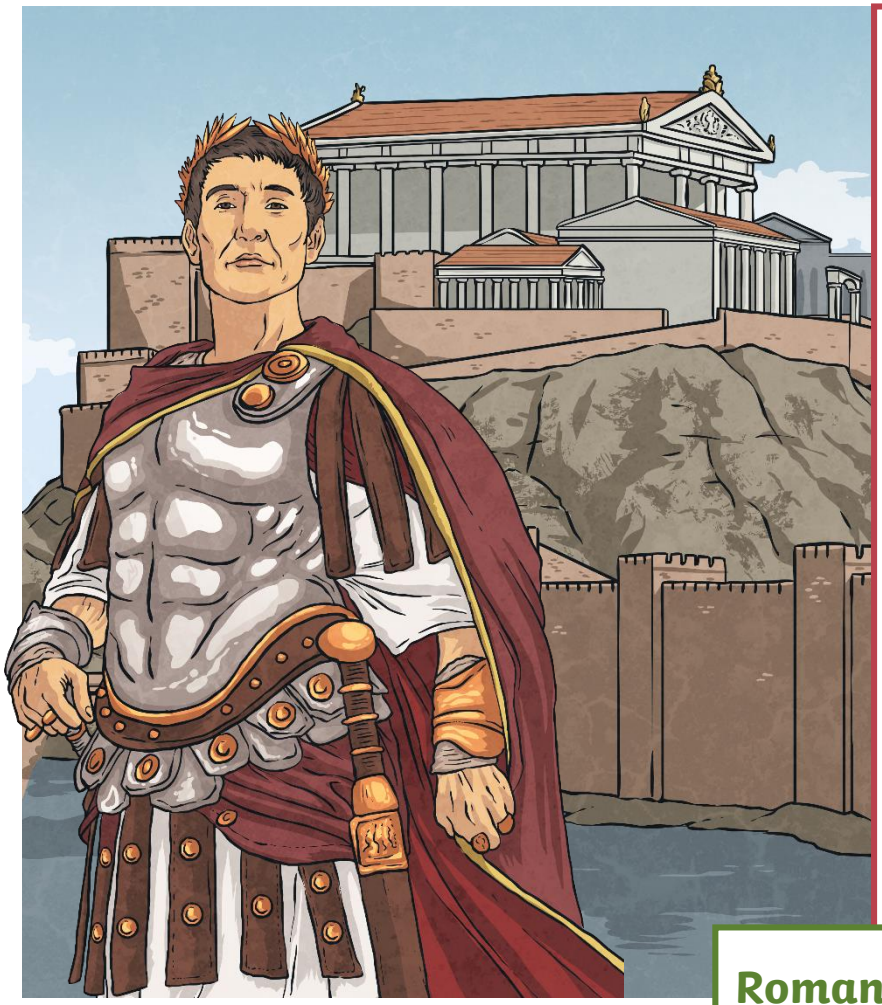

The Roman General Julius Caesar came across the sea to Britain. He wanted to make Britain a part of the Roman empire. He brought with him two **Roman legions**. ?

The Celts were living in Britain. They fought back bravely and the Romans returned to France, despite winning several battles.

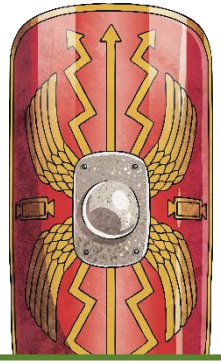

Roman legions – There were around 5000 soldiers in a Roman army legion.

X

54 BC: The Second Raid

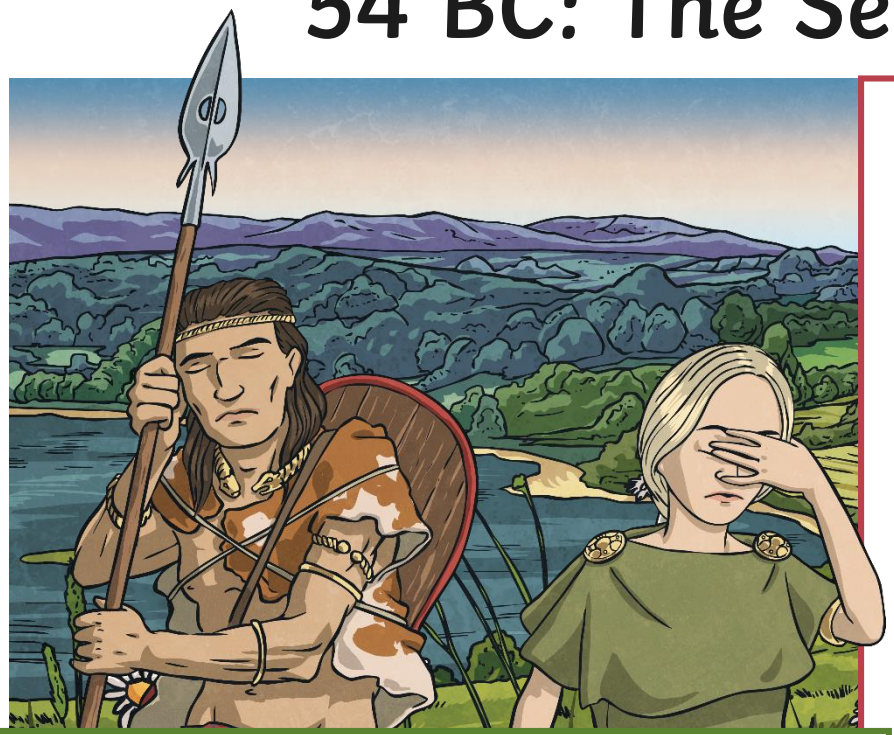

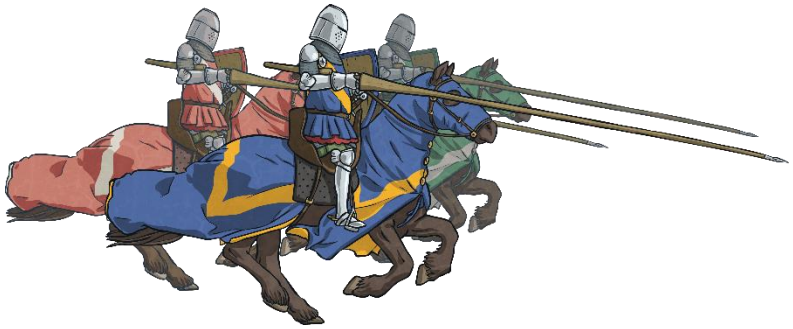

One year later, Julius Caesar came back across the sea. This time he brought with him five legions and 2000 **cavalrymen**.

The Roman army fought in south-east England and this time got to the other side of the river Thames.

The British tribes agreed to pay tributes to Rome and were left in peace. Caesar did not think Britain was worth a long war and he had other problems in the empire to deal with. The Celts opened up trading links with the Romans.

cavalrymen – Soldiers on horseback.

AD 43: The Third Attempt

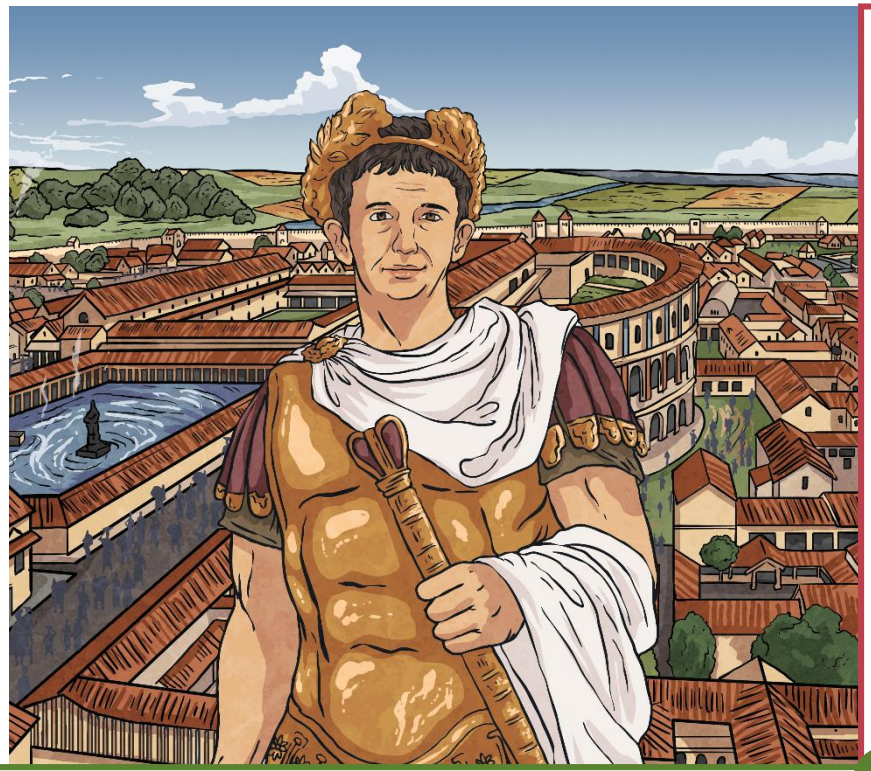

Nearly one hundred years later, the Romans returned. Emperor Claudius was now in charge and he was determined to make Britain part of the Roman empire. He sent General Aulus Plautius and four legions of soldiers, plus about the same number of **auxiliary soldiers**. They were split into three divisions. ?

Many Celtic tribes realised how strong this Roman army was and made deals to keep the peace. They agreed to obey Roman laws and pay taxes. In return, they were allowed to keep their kingdoms.

Auxiliary soldiers – People recruited from non-Roman tribes to reinforce the army or provide a specific skill. The Latin word 'auxilium' means 'help'.

x

Spread of the Roman Empire

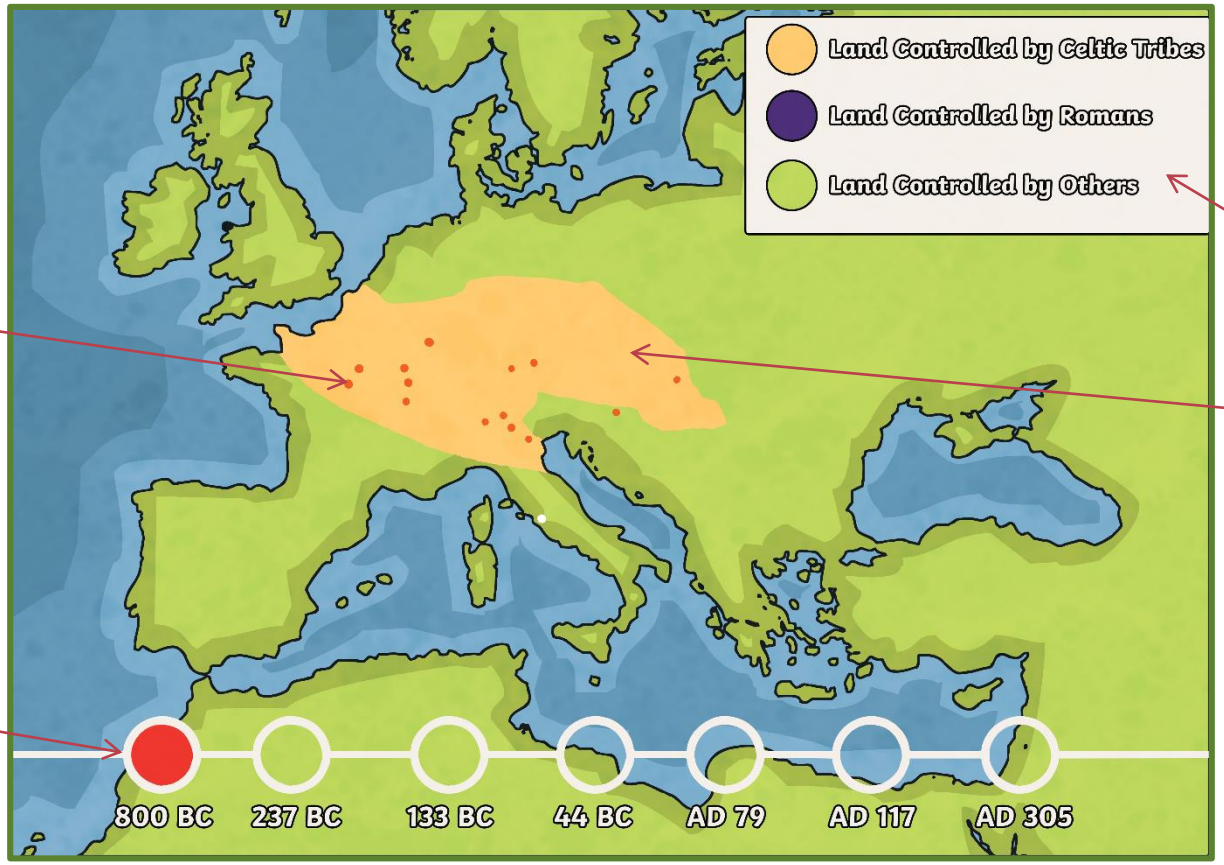

Whole Class

What features do you notice on this map?
What can you say about who owned land in 800 BC?

key

settlements

colour-coded

timeline

Spread of the Roman Empire

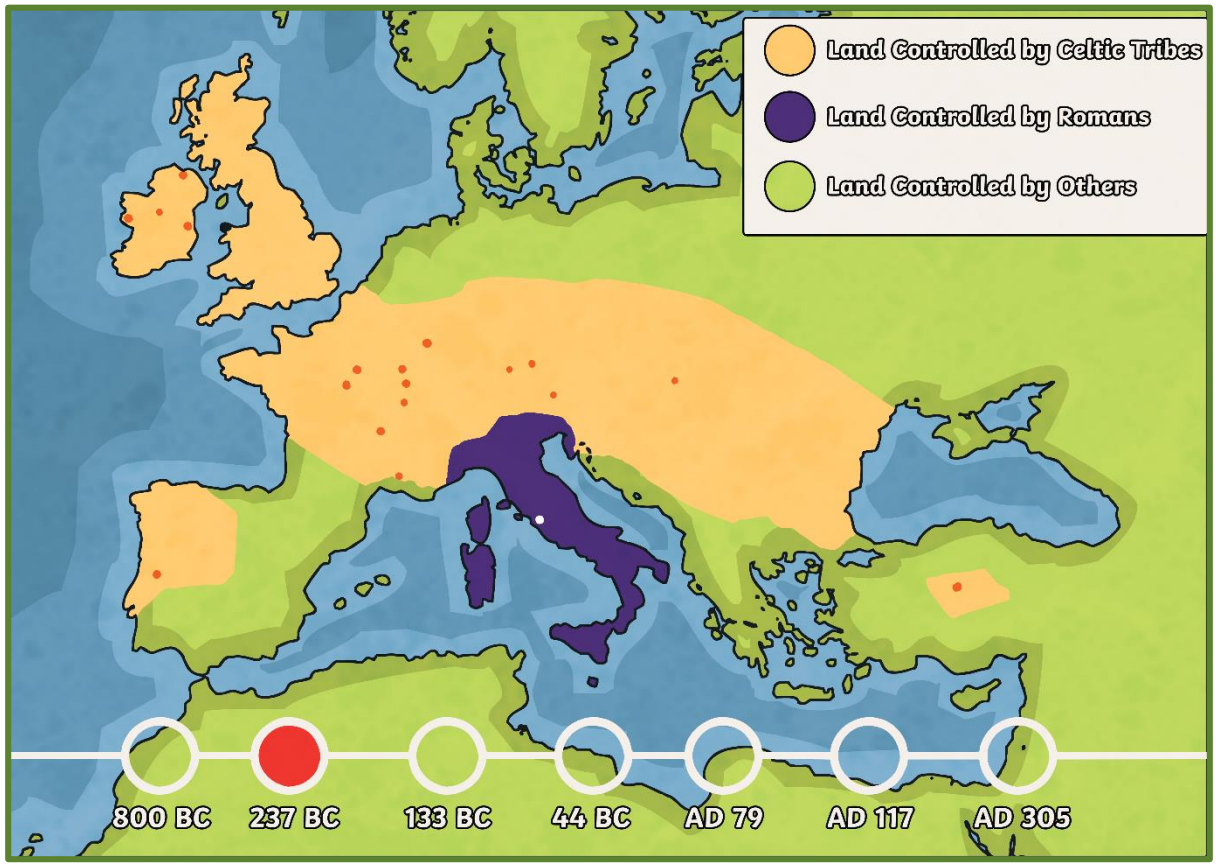

Whole Class

?

What do we notice now in 237 BC?

Spread of the Roman Empire

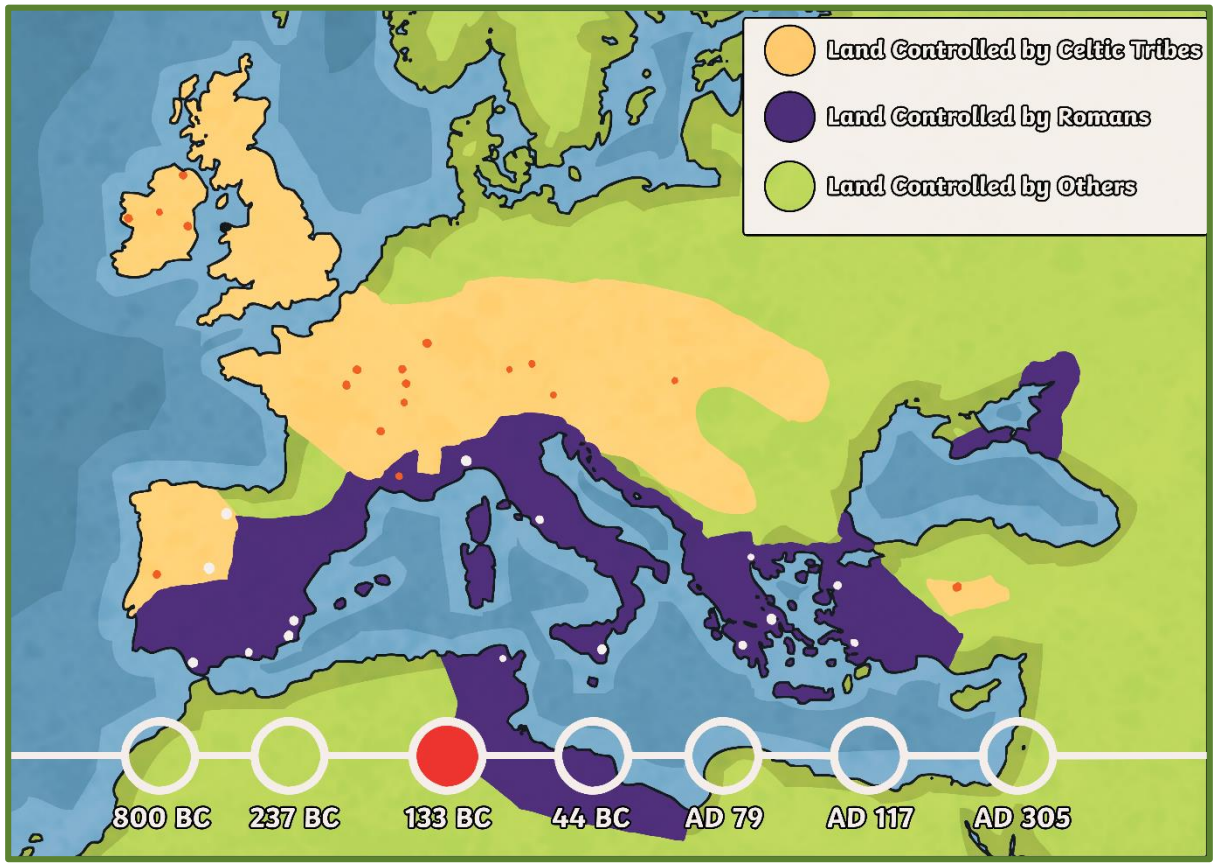

Whole Class

?

What has changed by 133 BC?

Spread of the Roman Empire

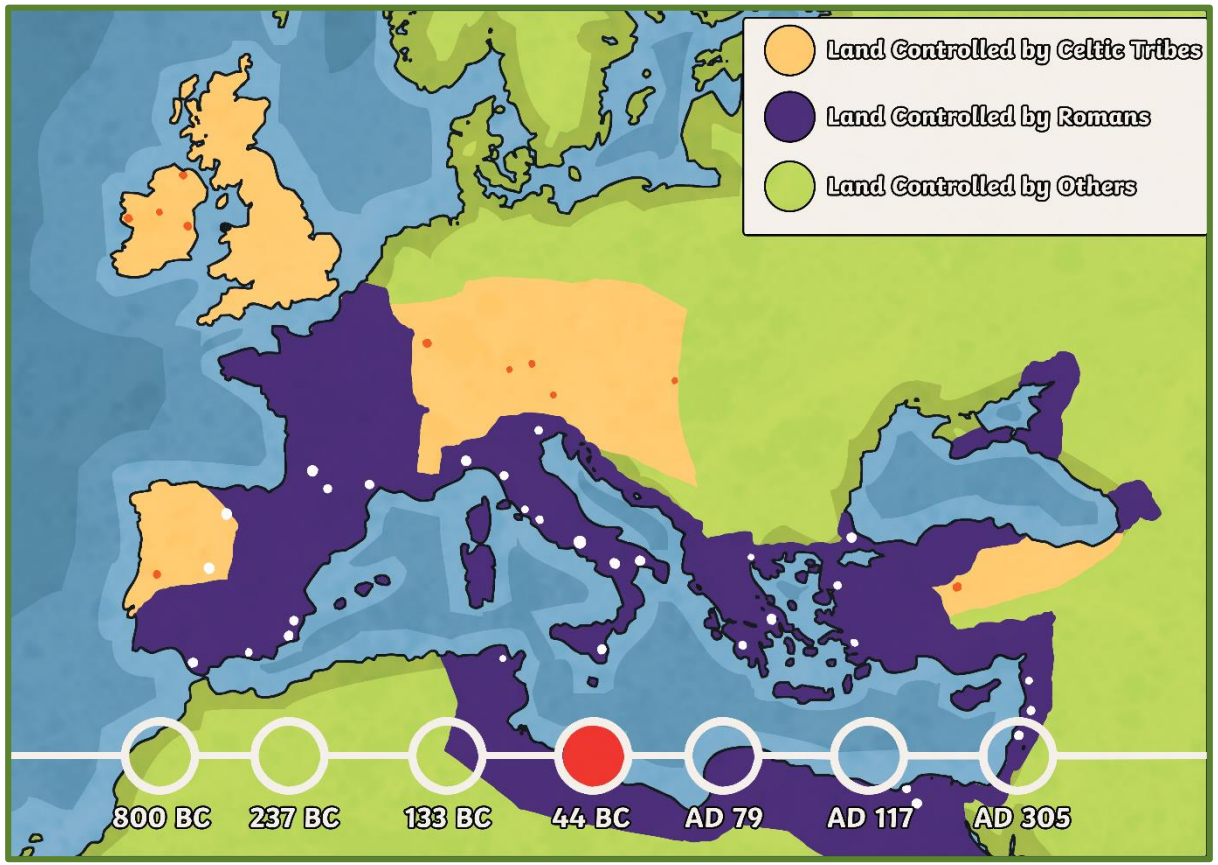

Whole Class

? What do you think is most significant about this map?

Spread of the Roman Empire

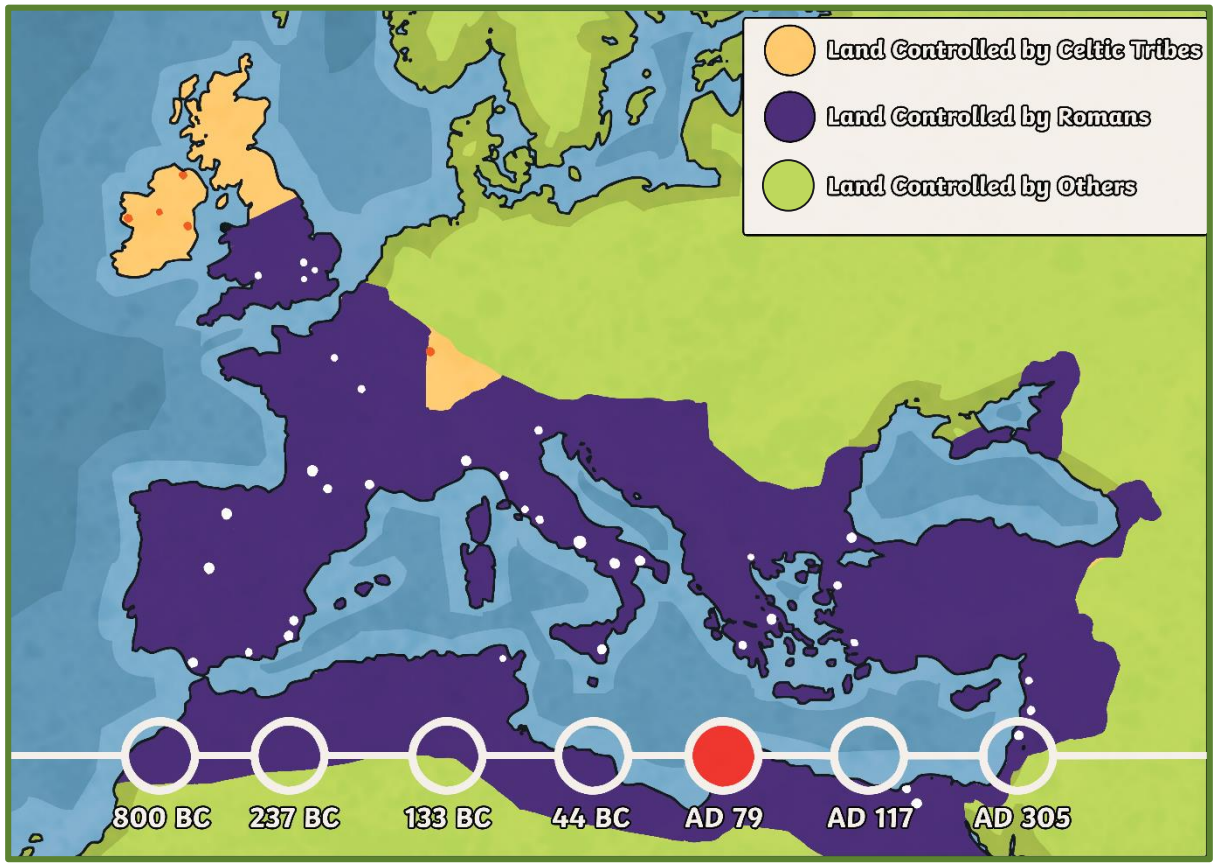

Whole Class

?

What can we say about the Celts in AD 79?

Spread of the Roman Empire

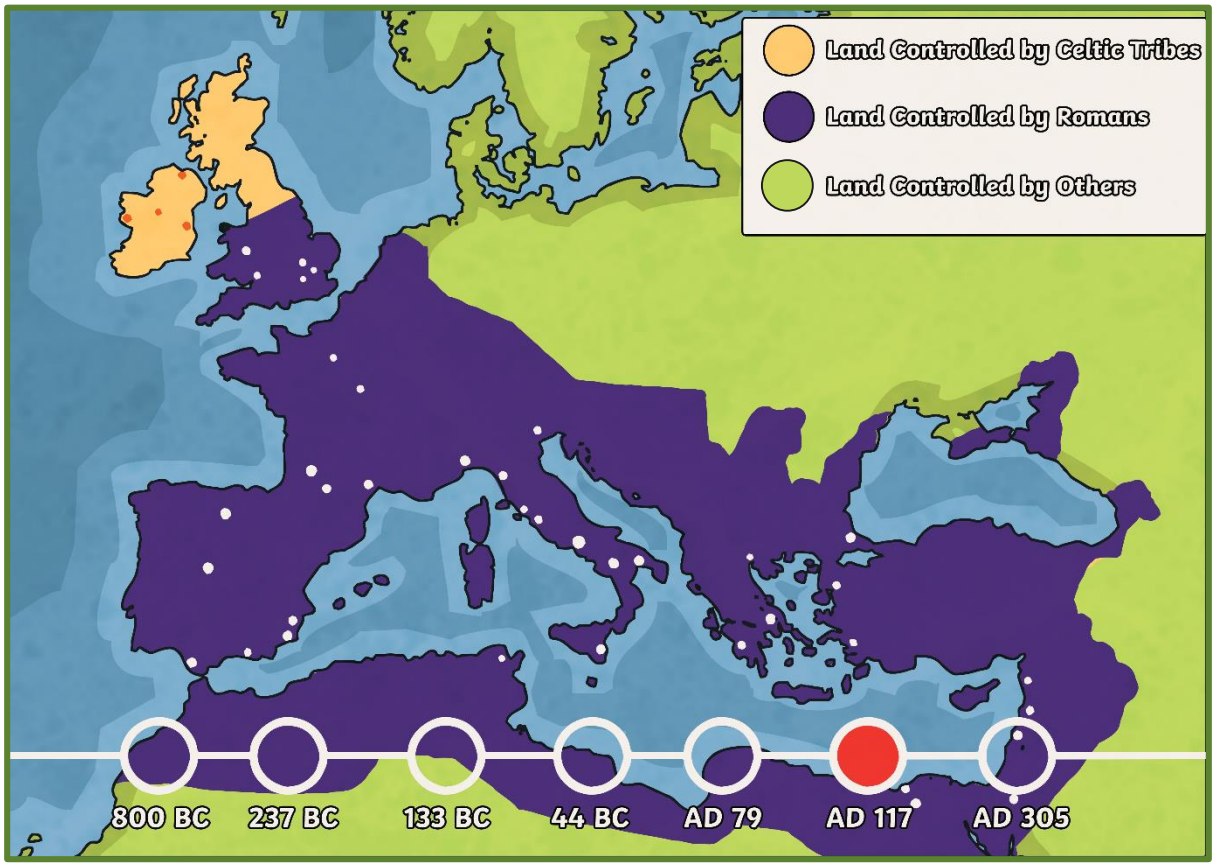

Whole Class

?

What can we say about the Celts in AD 117?

Spread of the Roman Empire

Whole Class

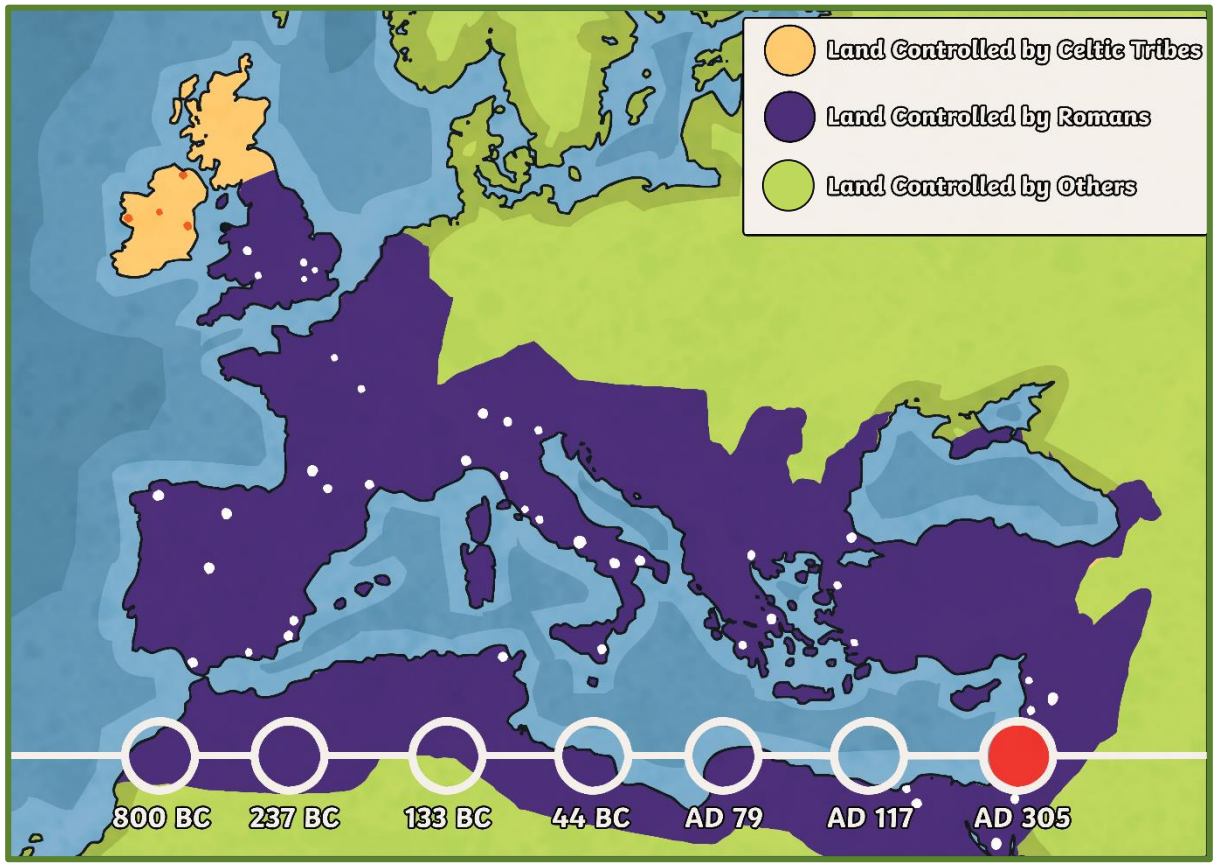

?

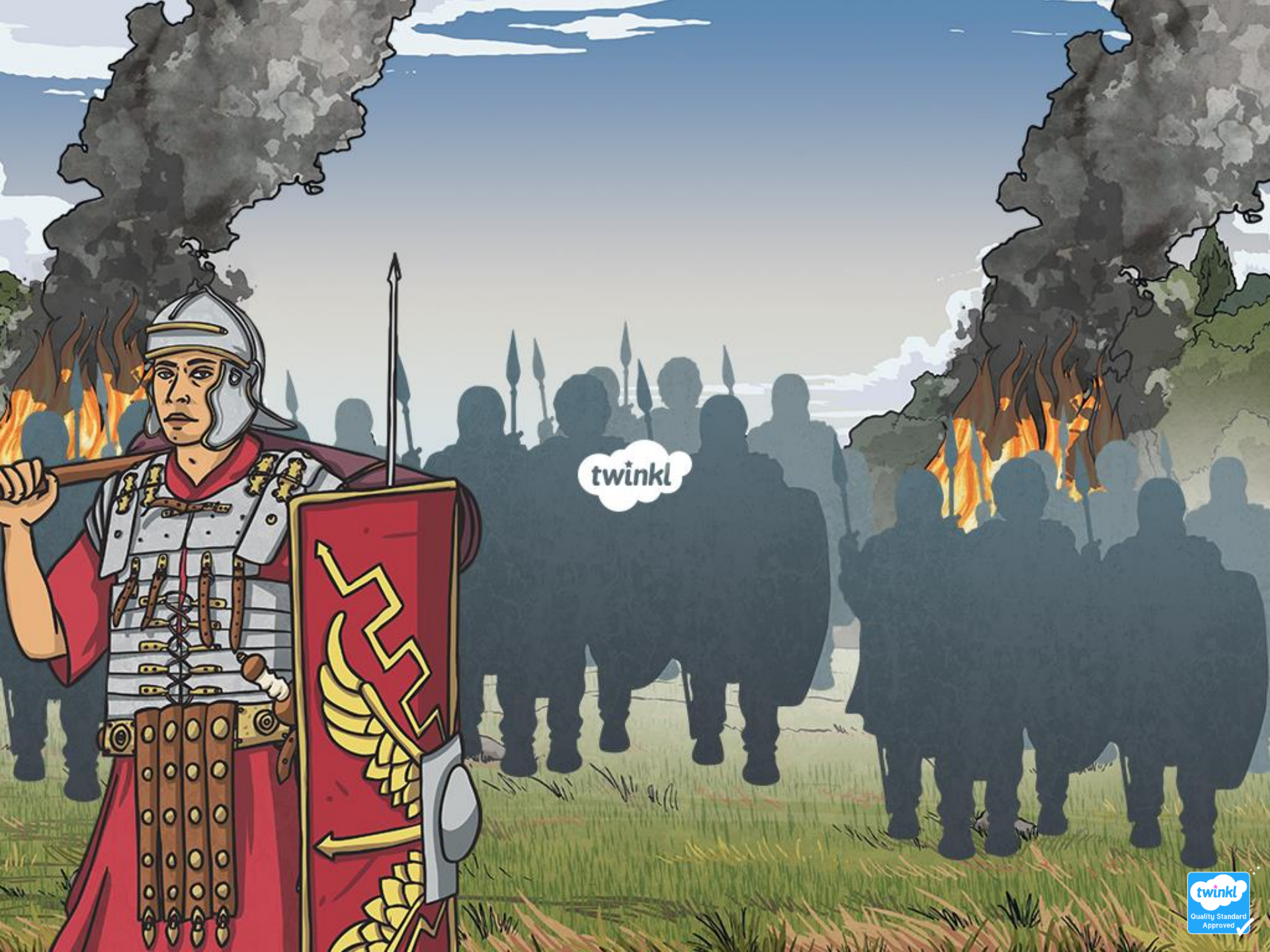

Where in the UK are the most important Roman cities?

twinkl
twinkl
Quality Standard
Approved