Telling the Time to 5 Minutes

© Classroom Secrets Limited 2019

Introduction

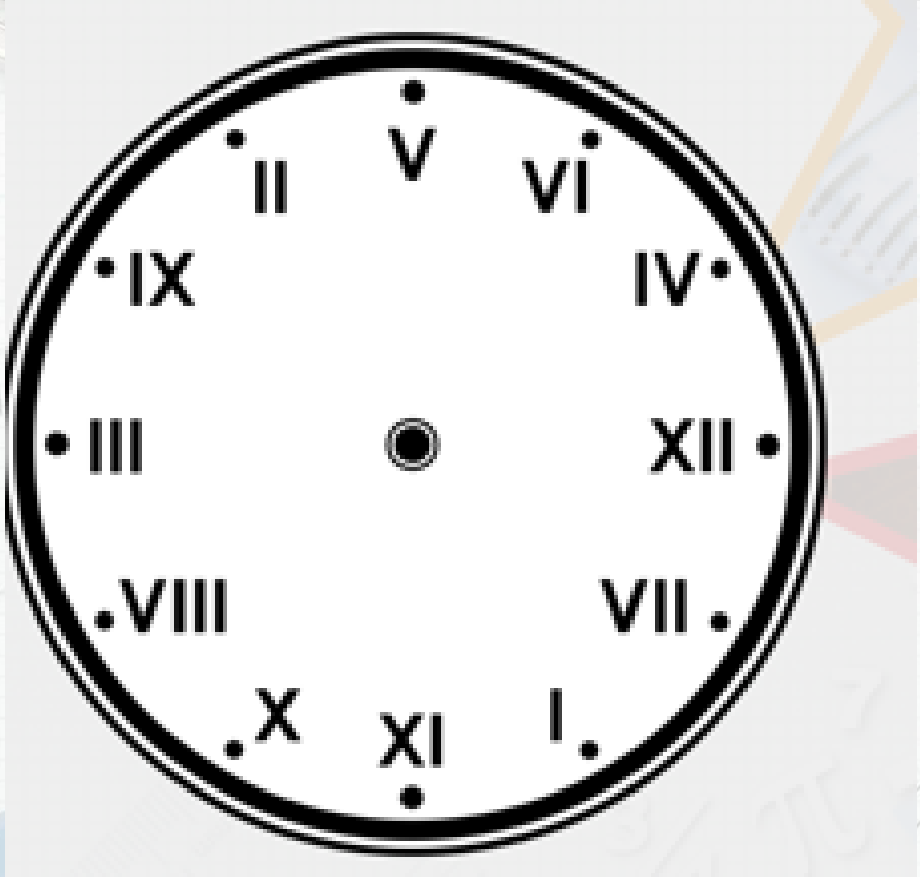

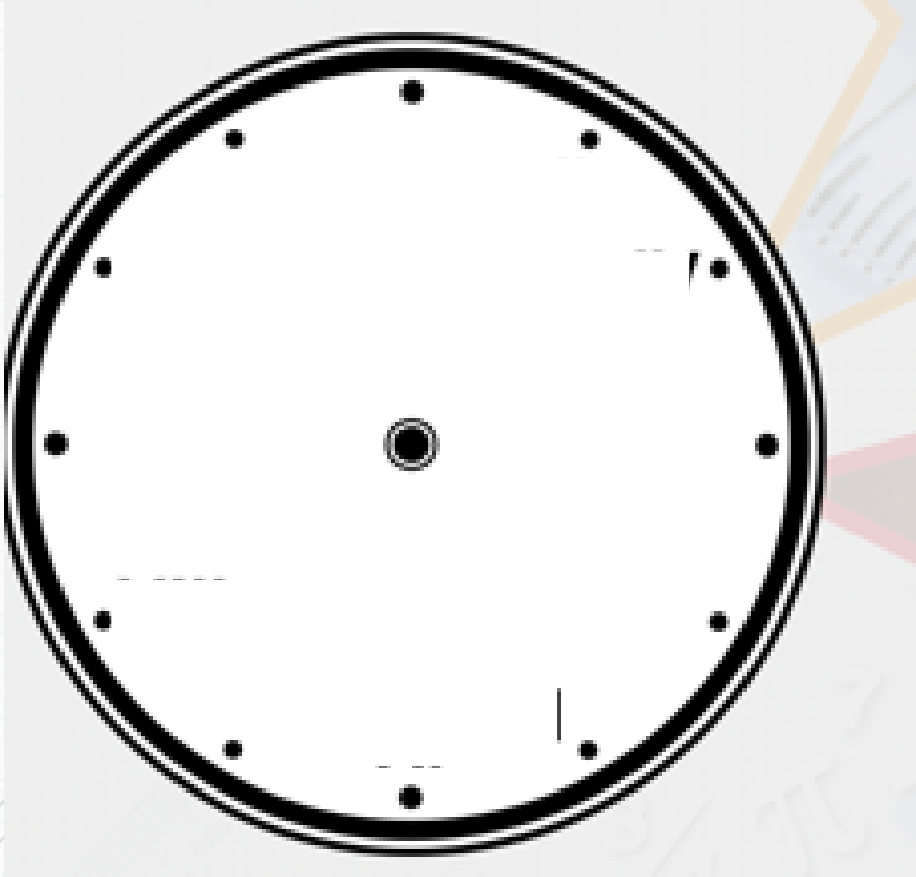

The Roman numerals on the clock face have been muddled up.

Put them back into the correct order.

© Classroom Secrets Limited 2019

Introduction

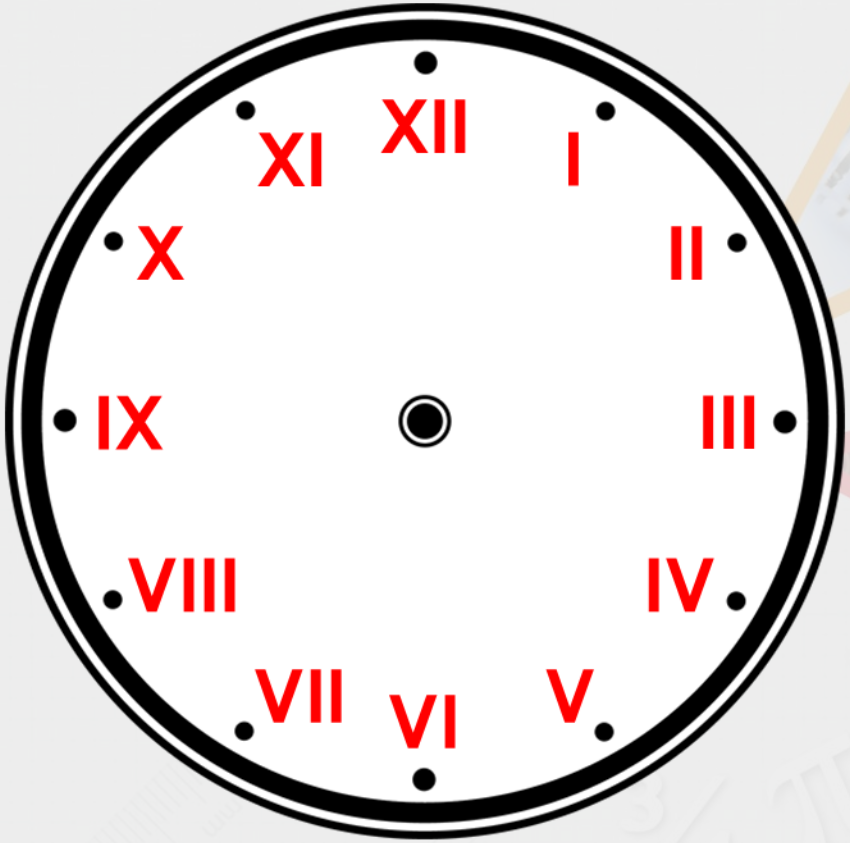

The Roman numerals on the clock face have been muddled up.

Put them back into the correct order.

© Classroom Secrets Limited 2019

Varied Fluency 1

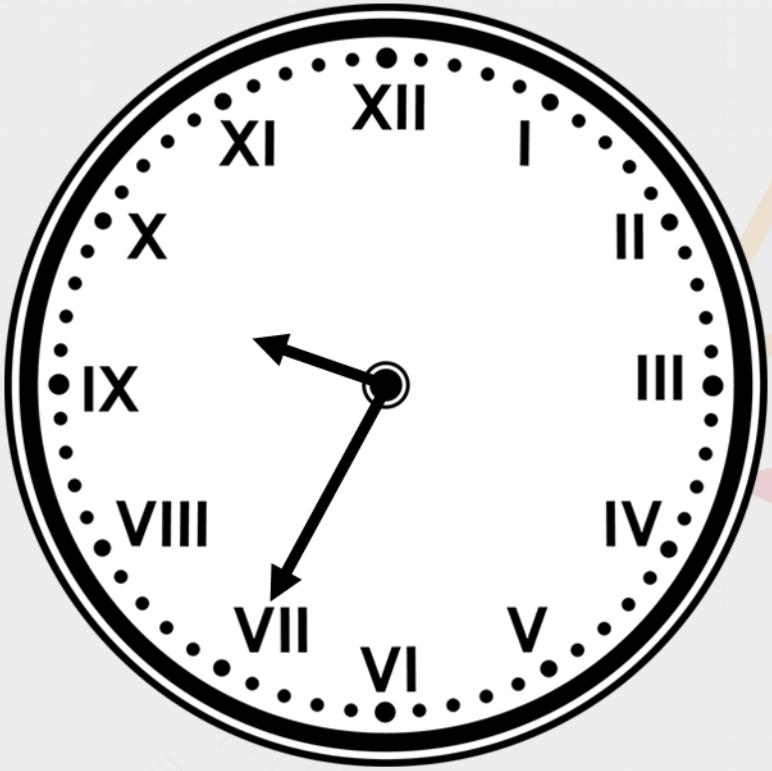

What time is shown on the clock?

© Classroom Secrets Limited 2019

Varied Fluency 1

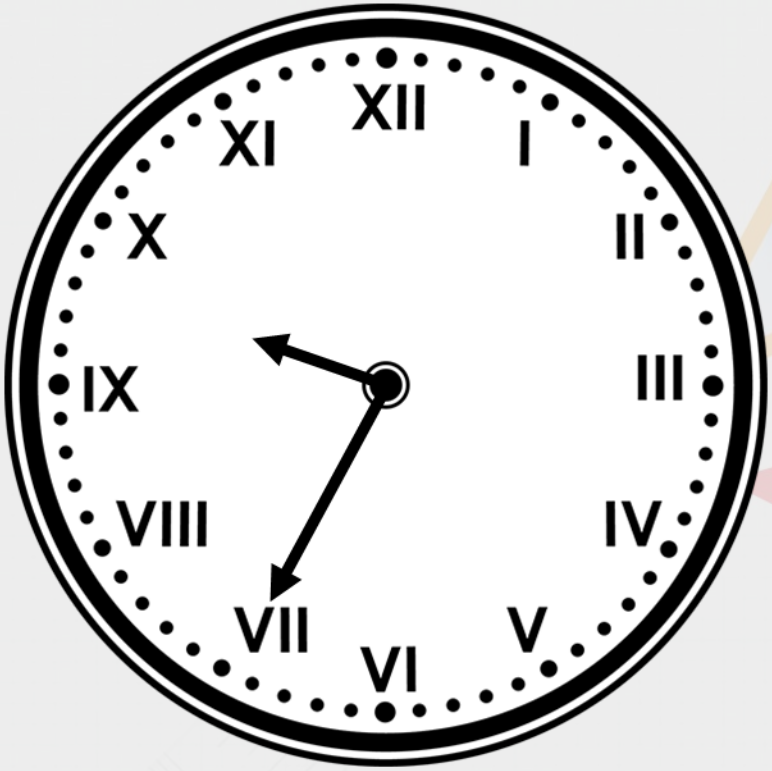

What time is shown on the clock?

Twenty-five minutes to ten

© Classroom Secrets Limited 2019

Varied Fluency 2

A clock shows the time twenty minutes past eight.

What number is the minute (big) hand pointing at?

VIII	III	IV

CLASSROOM Secrets
© Classroom Secrets Limited 2019

Varied Fluency 2

A clock shows the time twenty minutes past eight.

What number is the minute hand pointing at?

VIII	III	IV

© Classroom Secrets Limited 2019

Varied Fluency 3

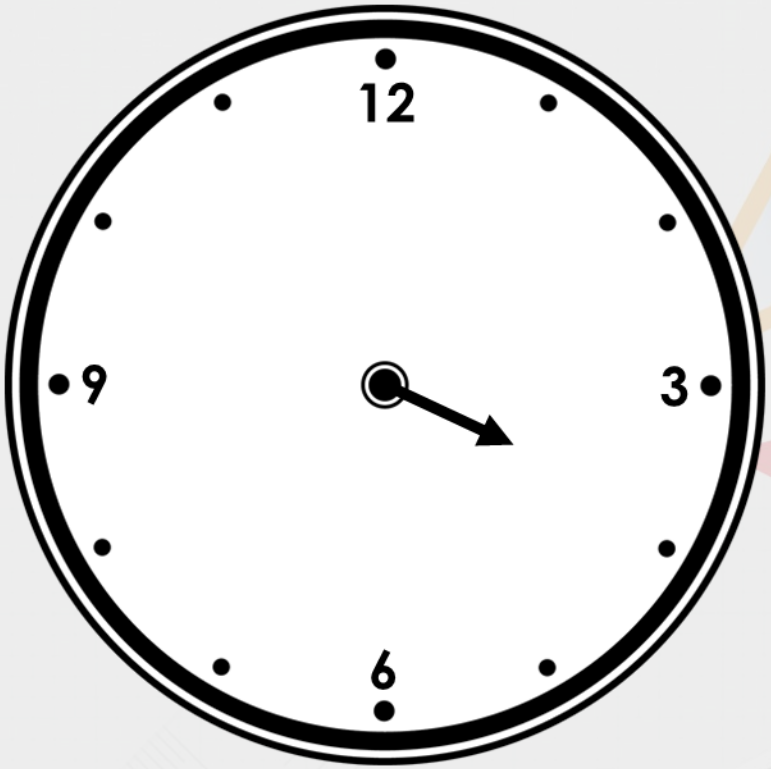

Where should the missing hand be on the clock so that it reads twenty minutes to four?
You could show it using the clock that you have made.

© Classroom Secrets Limited 2019

Varied Fluency 3

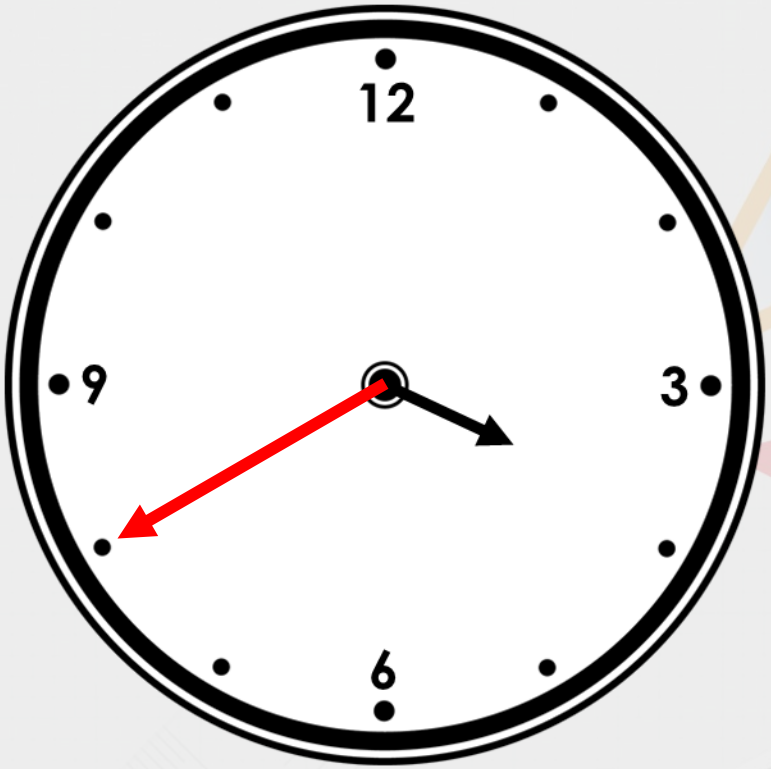

Where should the missing hand be on the clock so that it reads twenty minutes to four?

© Classroom Secrets Limited 2019

Varied Fluency 4

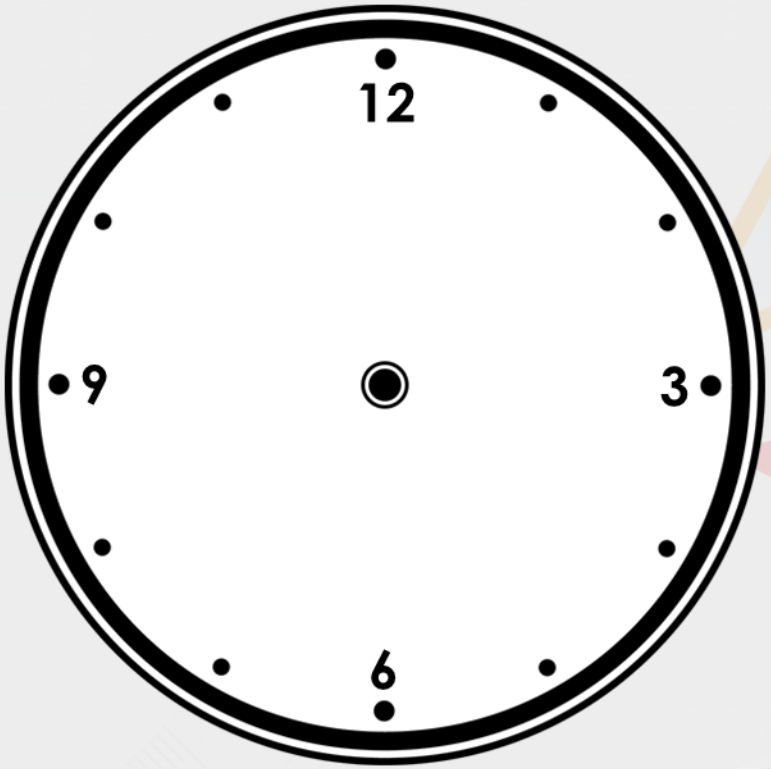

Where should the missing hands be on the clock so that it reads twenty-five minutes past six? You could show it using the clock that you have made.

© Classroom Secrets Limited 2019

Varied Fluency 4

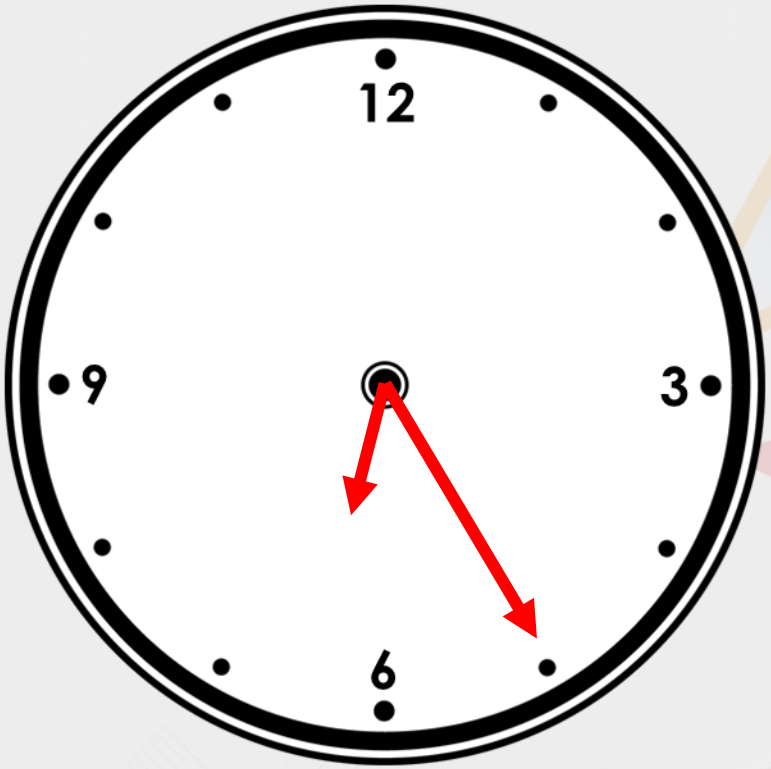

Where should the missing hand be on the clock so that it reads twenty-five minutes past six?

© Classroom Secrets Limited 2019

Problem Solving 1

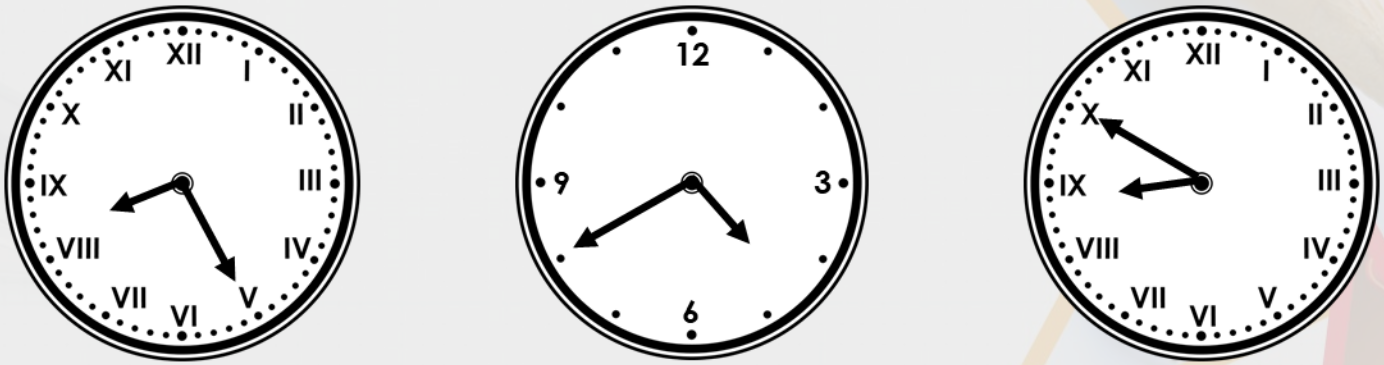

Find the odd one out.

A. Ten minutes to nine

B. Twenty-five minutes past eight

C. Twenty minutes to five

D. Twenty minutes to four

CLASSROOM Secrets
© Classroom Secrets Limited 2019

Problem Solving 1

Find the odd one out.

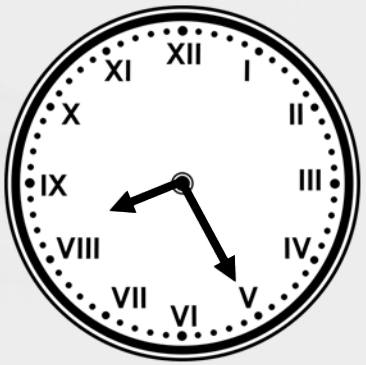

B

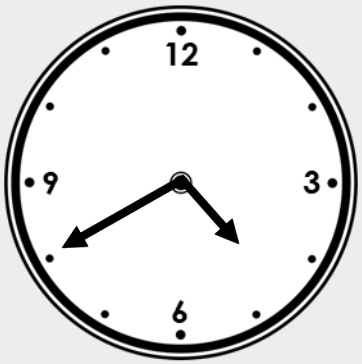

C

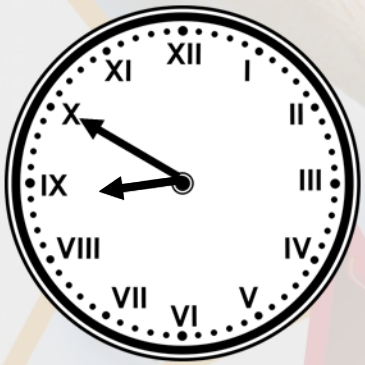

A

A. Ten minutes to nine

B. Twenty-five minutes past eight

C. Twenty minutes to five

D. Twenty minutes to four

CLASSROOM Secrets
© Classroom Secrets Limited 2019

Reasoning 1

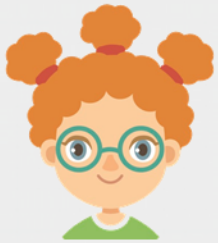

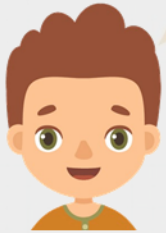

Fay and Nick are drawing twenty-five minutes past nine on a clock.

Fay says,

The minute hand will point at V.

Nick says,

The minute hand will point at IX.

Who is correct? Explain why.

CLASSROOM Secrets
© Classroom Secrets Limited 2019

Reasoning 1

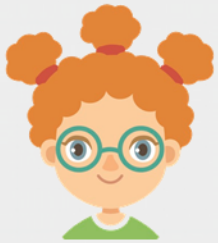

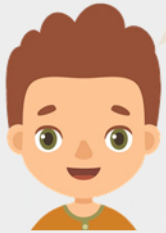

Fay and Nick are drawing twenty-five minutes past nine on a clock.

Fay says,

The minute hand will point at V.

Nick says,

The minute hand will point at IX.

Who is correct? Explain why.

Fay is correct because the minute hand needs to point at the V or 5 for 25 minutes past. Nick is describing quarter to.

CLASSROOM Secrets
© Classroom Secrets Limited 2019

Reasoning 2

Yolanda is seeing a movie that starts at quarter past six.

What is the best time for her to arrive?

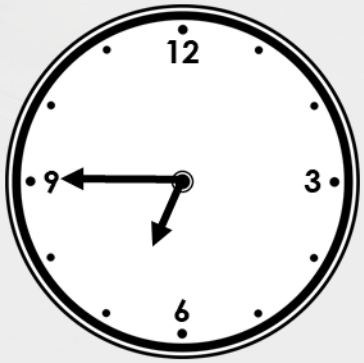

A

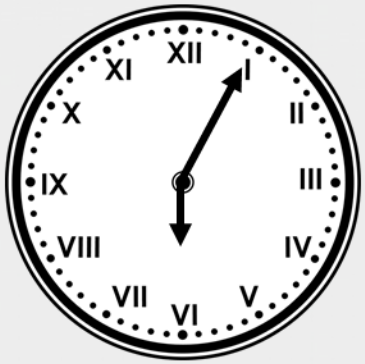

B

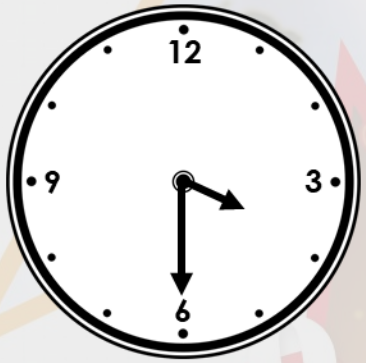

C

Explain why.

© Classroom Secrets Limited 2019

Reasoning 2

Yolanda is seeing a movie that starts at quarter past six.

What is the best time for her to arrive?

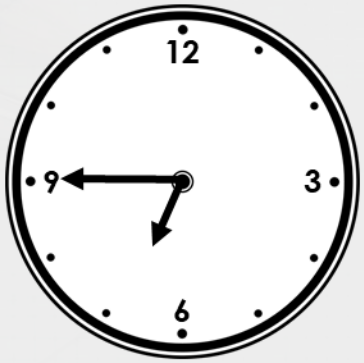

A

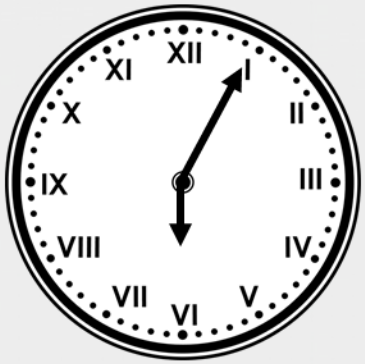

B

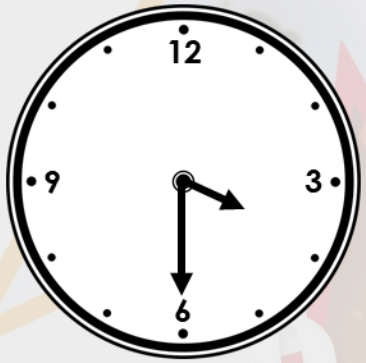

C

Explain why.

B because she will arrive 10 minutes before the film. She will be half an hour late if she gets there at quarter to seven (A) and too early if she gets there at half past three (C).

CLASSROOM Secrets
© Classroom Secrets Limited 2019