Bullet Train Times - **Answers**

What times are the trains due to arrive?

1.

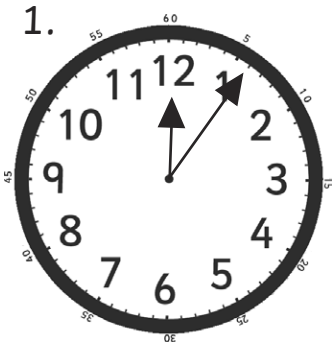

6

minutes past 12

2.

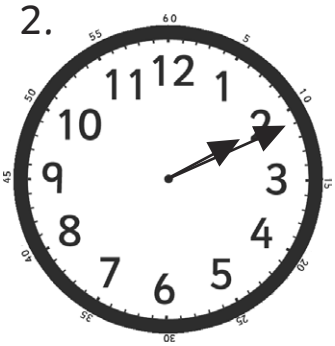

11

minutes past 2

3.

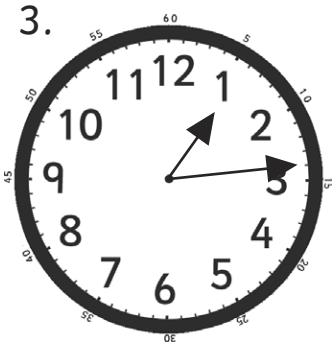

14

minutes past 1

4.

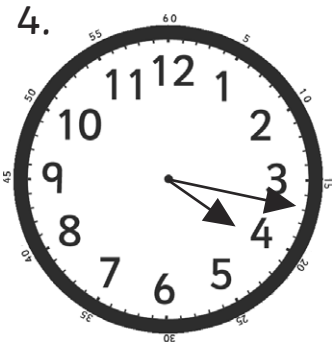

17

minutes past 4

5.

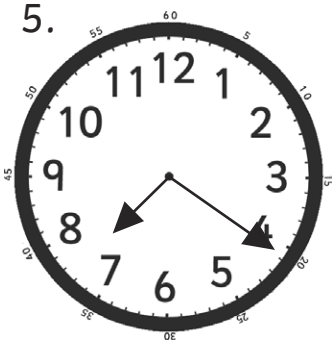

21 minutes past 7

6.

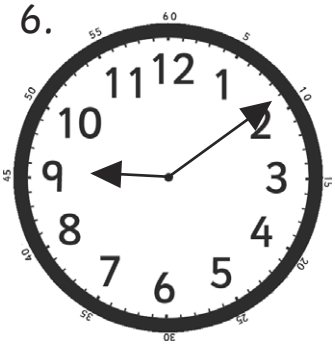

9 minutes past 9

7.

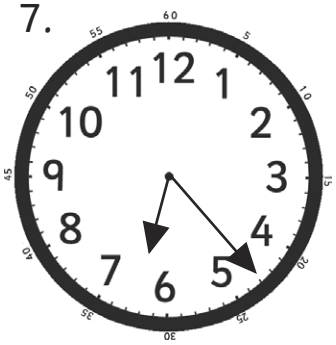

23 minutes past 6

8.

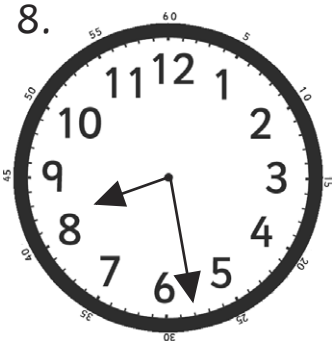

28 minutes past 8

Draw the hands on these clocks to show the exact time.

9.

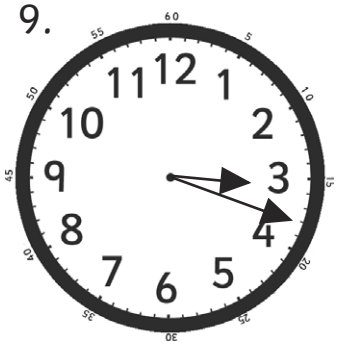

18 minutes past 3

10.

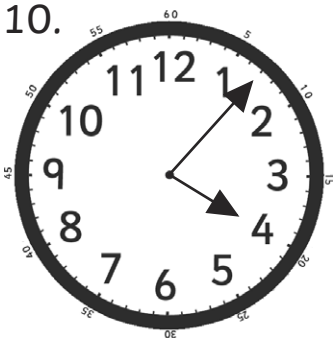

7 minutes past 4

11.

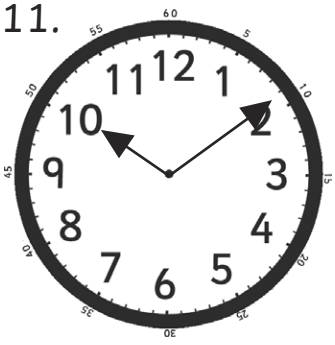

9 minutes past 10

12.

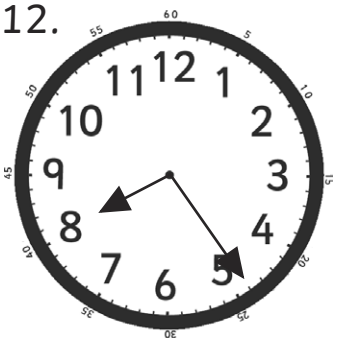

24 minutes past 8

visit twinkl.com

Bullet Train Times - **Answers**

What times are the trains due to arrive?

1.

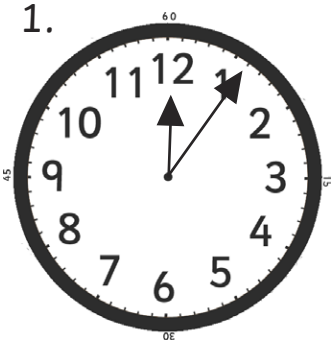

6

minutes past 12

2.

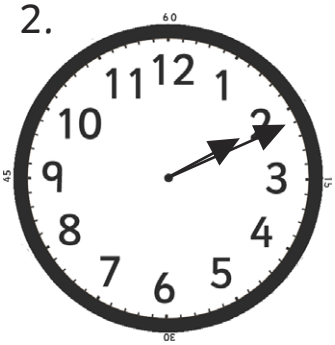

11

minutes past 2

3.

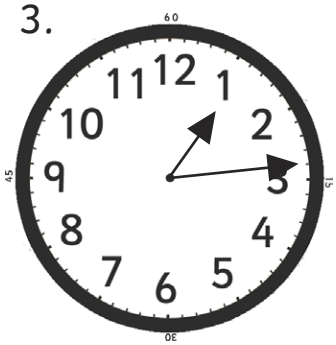

14

minutes past 1

4.

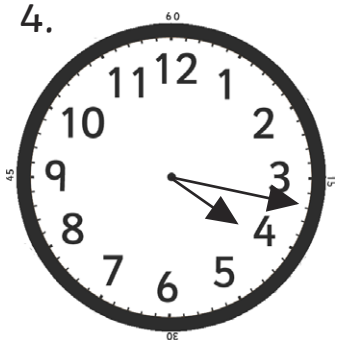

17

minutes past 4

5.

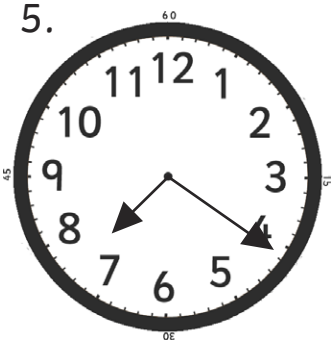

21 minutes past 7

6.

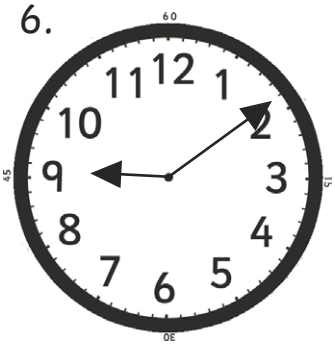

9 minutes past 9

7.

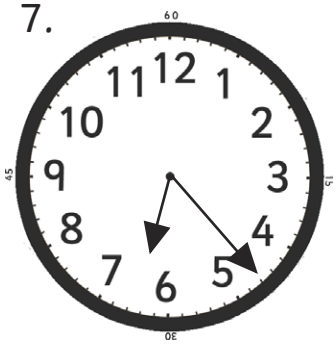

23 minutes past 6

8.

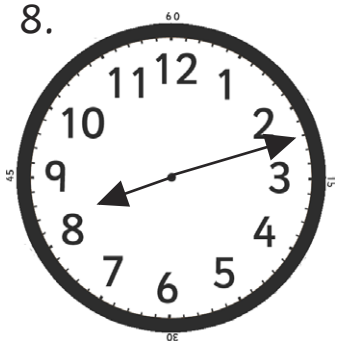

12 minutes past 8

Draw the hands on these clocks to show the exact time.

9.

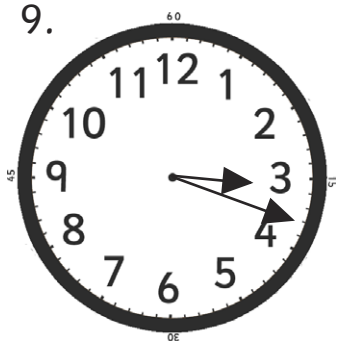

18 minutes past 3

10.

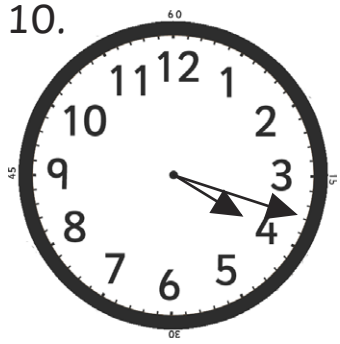

18 minutes past 4

11.

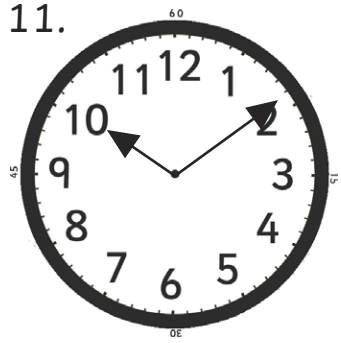

9 minutes past 10

12.

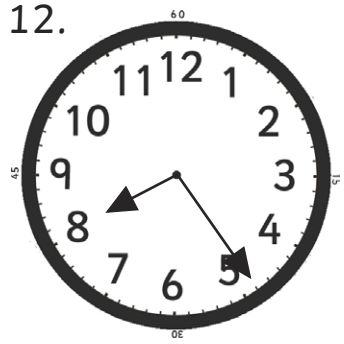

24 minutes past 8

visit twinkl.com

Bullet Train Times - **Answers**

What times are the trains due to arrive?

1.

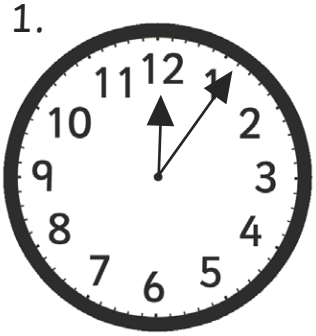

6 minutes past 12

2.

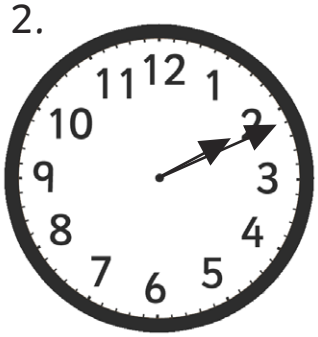

11 minutes past 2

3.

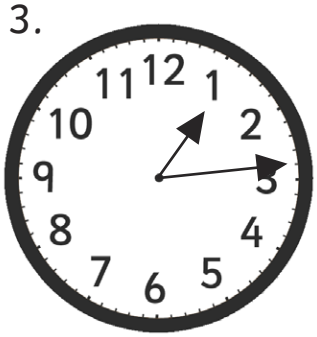

14 minutes past 1

4.

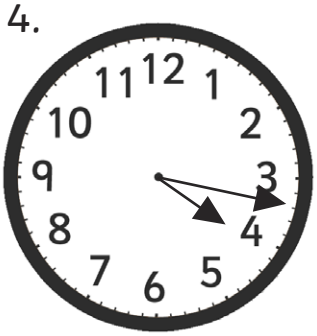

17 minutes past 4

Draw the hands on these clocks to show the exact time.

5.

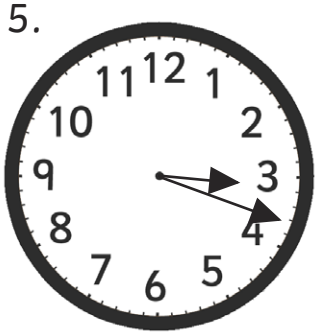

18 minutes past 3

6.

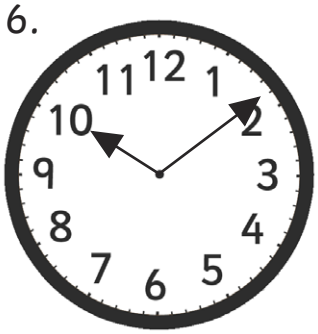

9 minutes past 10

7.

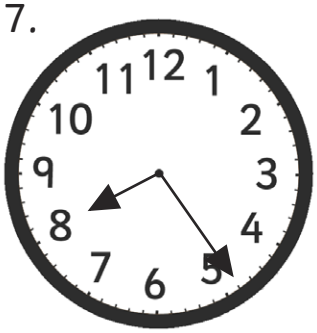

24 minutes past 8

8.

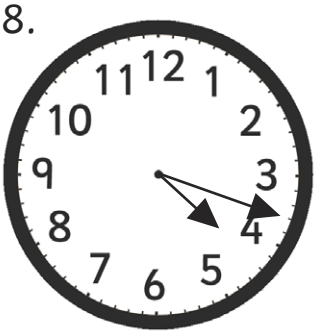

18 minutes past 4

9.

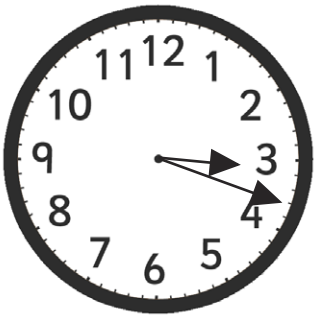

A train was supposed to arrive at 6 minutes past 3, but was delayed by 12 minutes. Draw on the hands to show when it will arrive.

10.

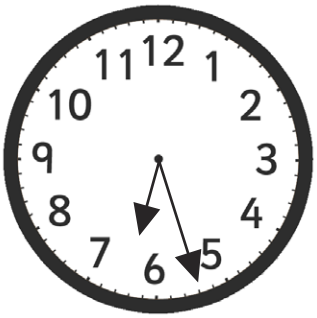

Another train was supposed to arrive at 3 minutes past 6, but was delayed by 24 minutes. Draw on the hands to show when it will arrive.

visit twinkl.com