Telling the Time Half-Past Onwards

Underneath each clock, write the time shown.

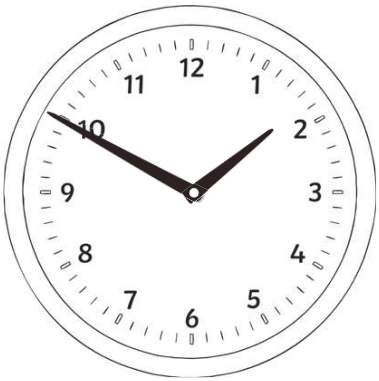

E.g. 10 minutes to 2.

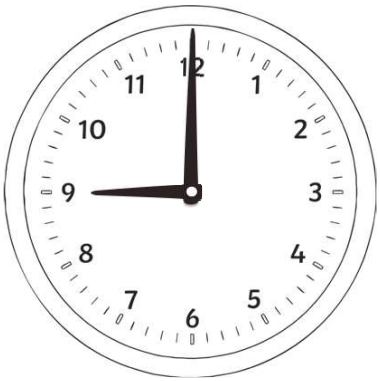

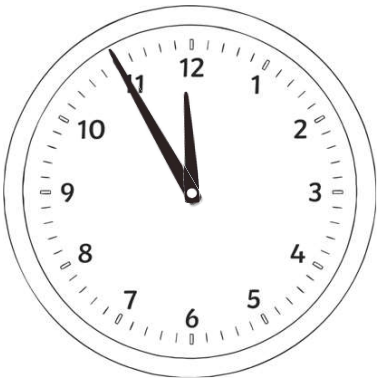

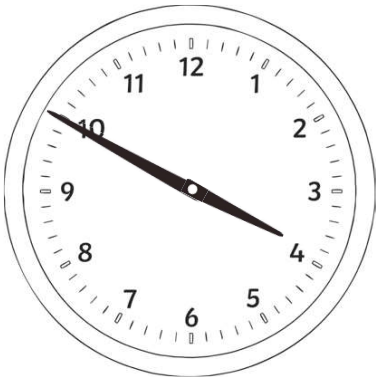

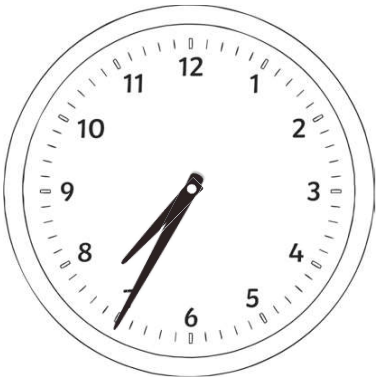

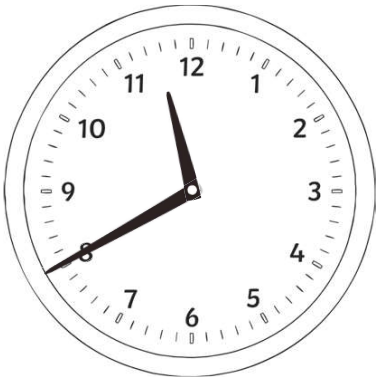

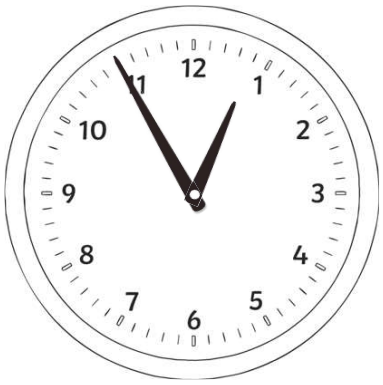

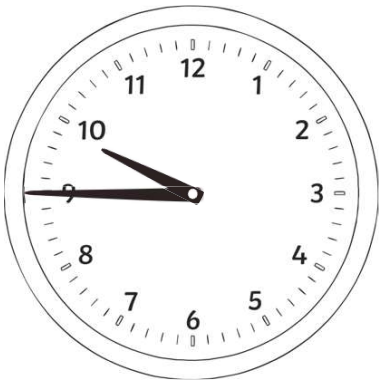

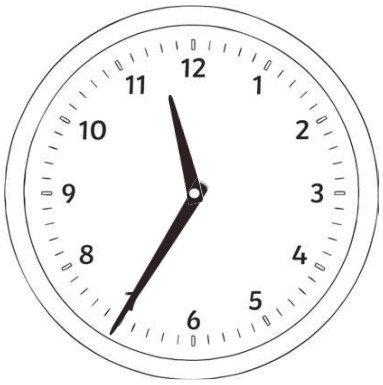

Telling the Time Half-Past Onwards Answers

Underneath each clock, write the time shown.

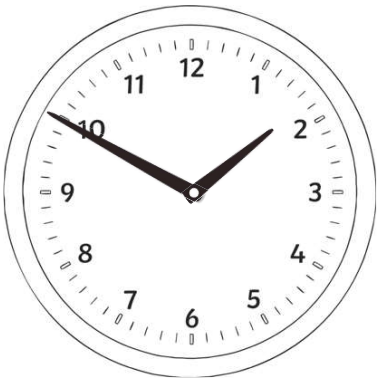

E.g. 10 minutes to 2.

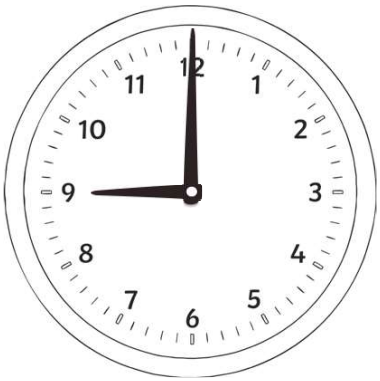

9 o'clock.

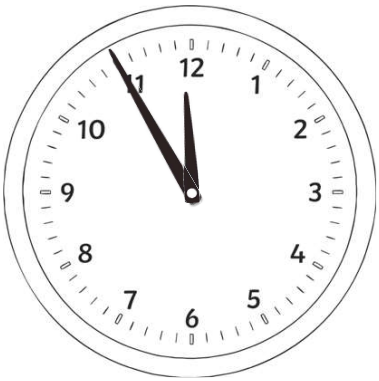

5 minutes to 12.

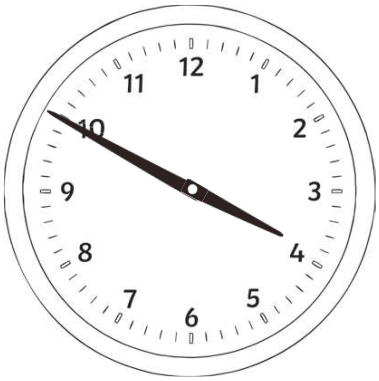

10 minutes to 4.

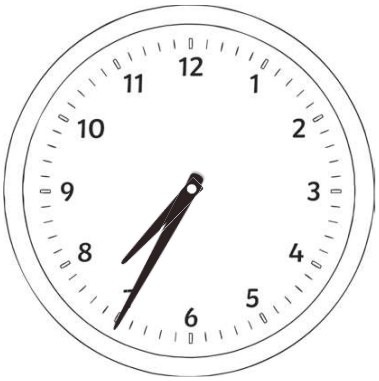

25 minutes to 8.

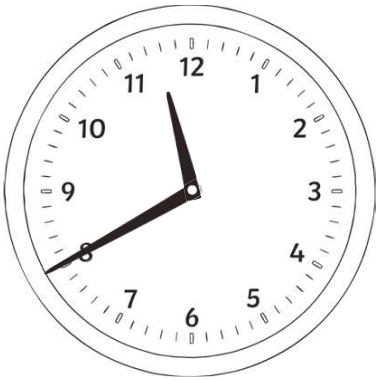

20 minutes to 12.

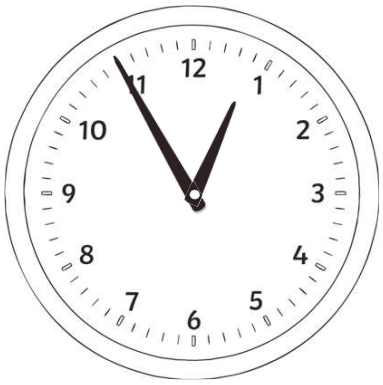

5 minutes to 1.

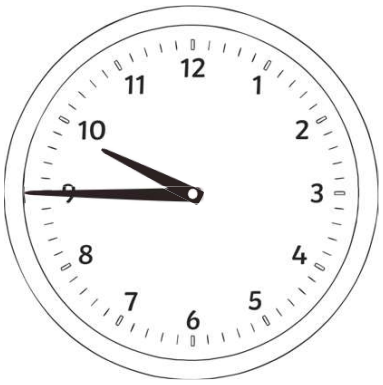

Quarter to 10.

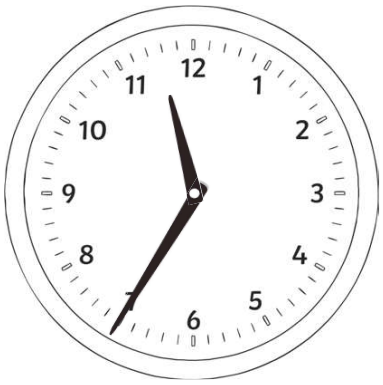

25 minutes to 12.